CHINESE LANGUAGE WEEK 2021

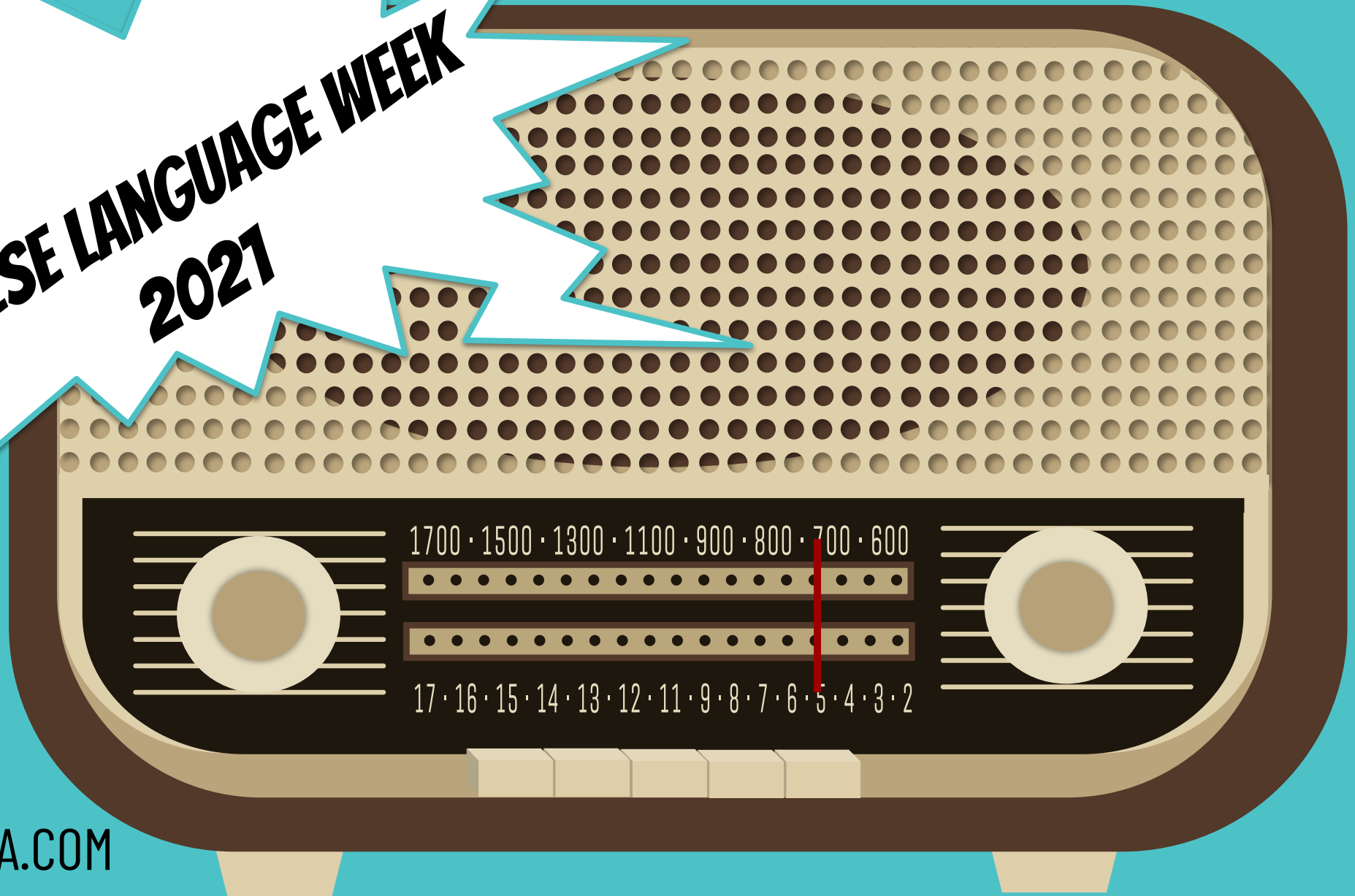

SLIDESMANIA.COM

For teachers

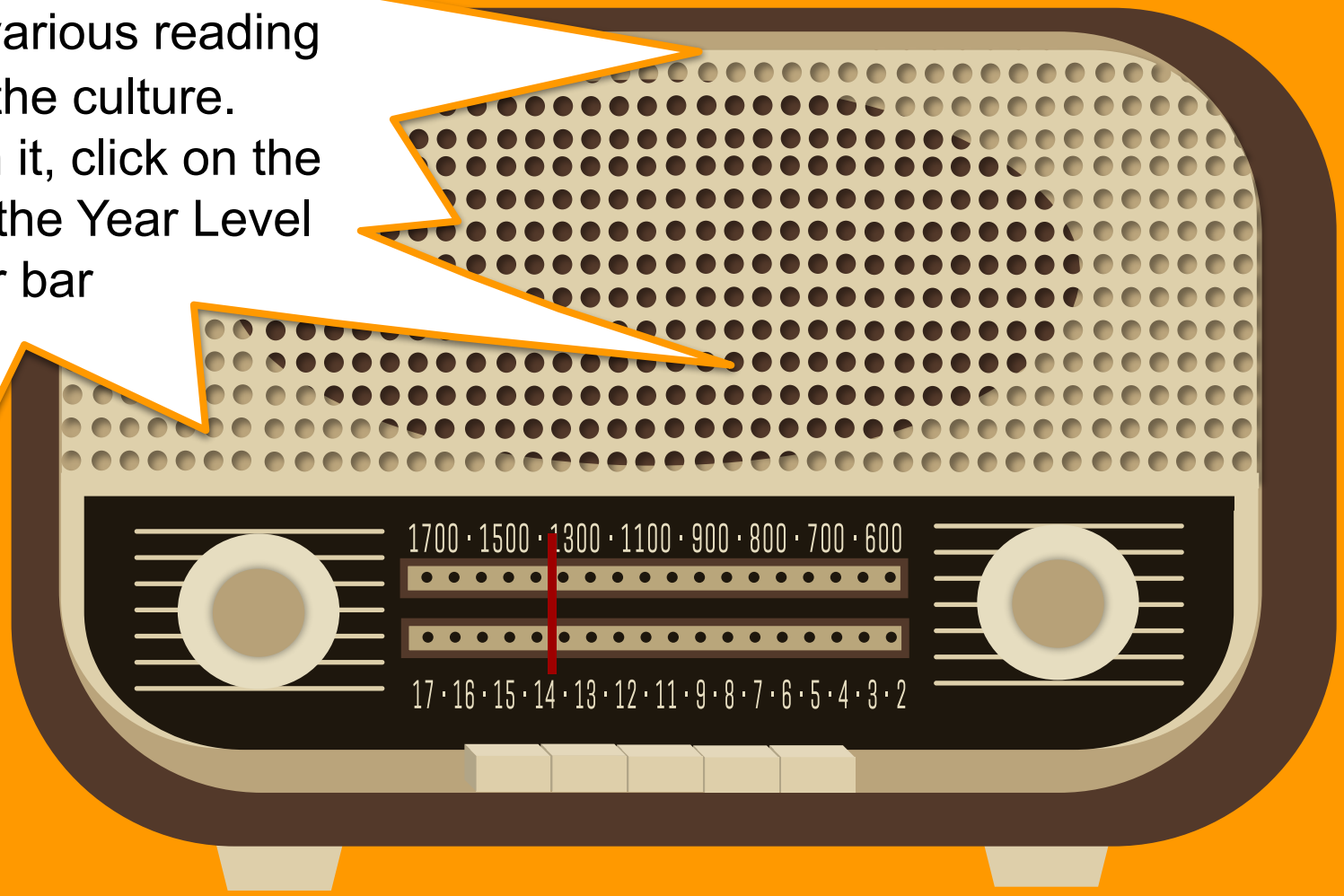

Open this link for various reading resources about the culture.
Note: when you open it, click on the relevant culture and the Year Level on the filter bar

SLIDESMANIA.COM

Research Questions - a Challenge for All

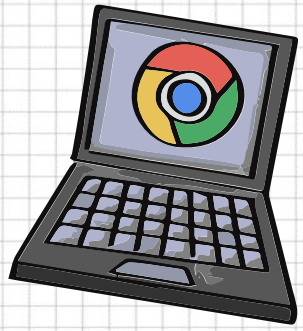

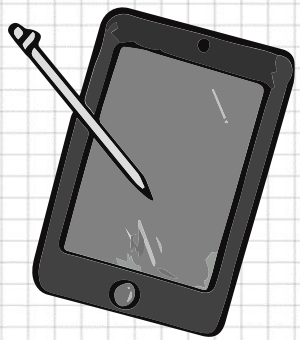

1. What is the name of the festival that is usually celebrated between mid-September and early October in the Gregorian calendar? (tip: it is a festival on August 15th in the Lunar calendar)
2. List three movies that involves martial arts.
3. 春夏秋冬 and 东南西北 means? Find the meaning/pinyin pronunciation and its corresponding form in another language.
4. The Chinese flag has five yellow stars and a red background, what is the meaning of each element?
5.

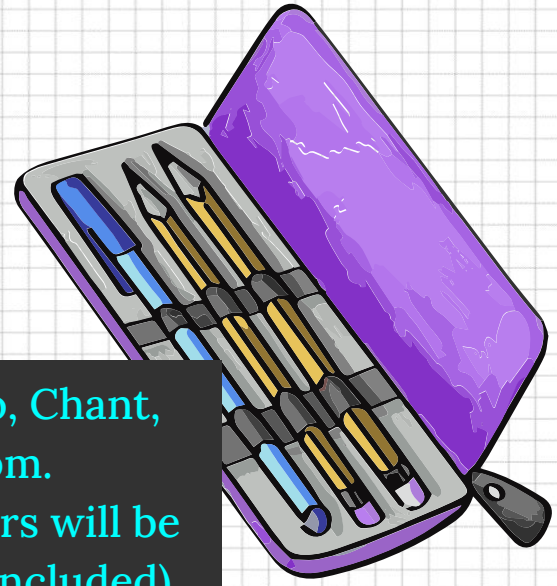

Find 5 other dialects in the Chinese language (excluding Mandarin) and mark where it is mostly used on the map.

How to Enter: Find the answers to all the questions. You can make a Google Slide, Docs, Video, Chant, Song (all formats, you name it!). Send it to mli@fps.school.nz by Thursday 30th September 12pm. Bronze/Silver/Gold winners for two categories (Students and Teachers/other adults). Winners will be announced on Friday 1st October 12pm during our Schoolwide Google Meet. (mystery prizes included)

SLIDESMANIA.COM - Jennifer Leban & Omar Lopez

For students

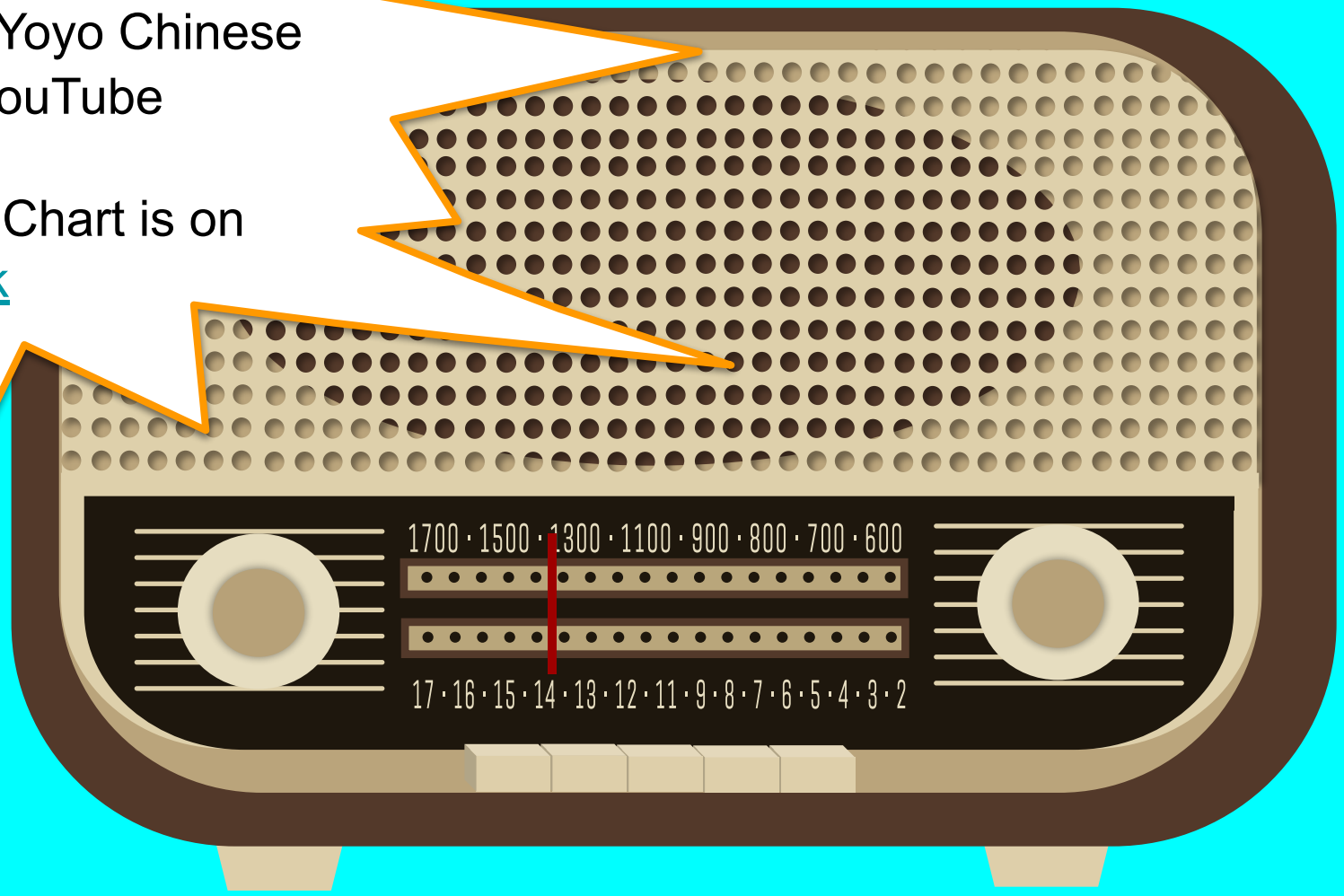

Open this link for Yoyo Chinese Learning on YouTube

Interactive Pinyin Chart is on this link

SLIDESMANIA.COM

Choose your favourite playlist

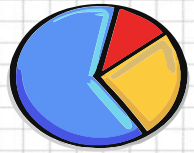

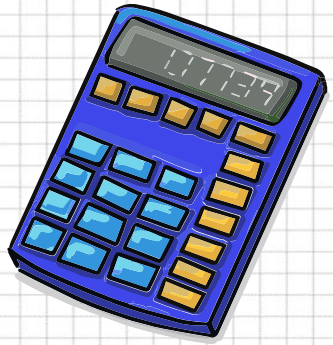

Click on the pictures to take you to the playlists (NOTE: one of the Official Videos were filmed in Auckland, can you identify it?)

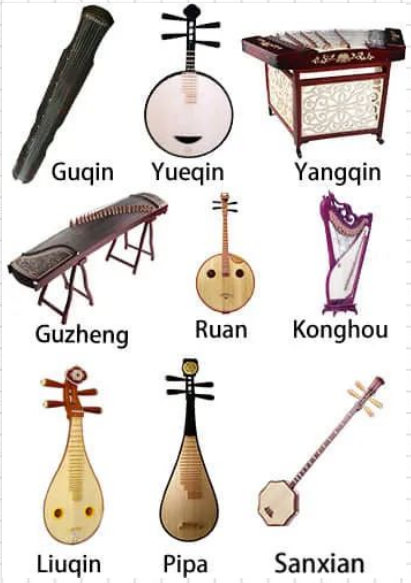

Traditional Music

(pre 1970s)

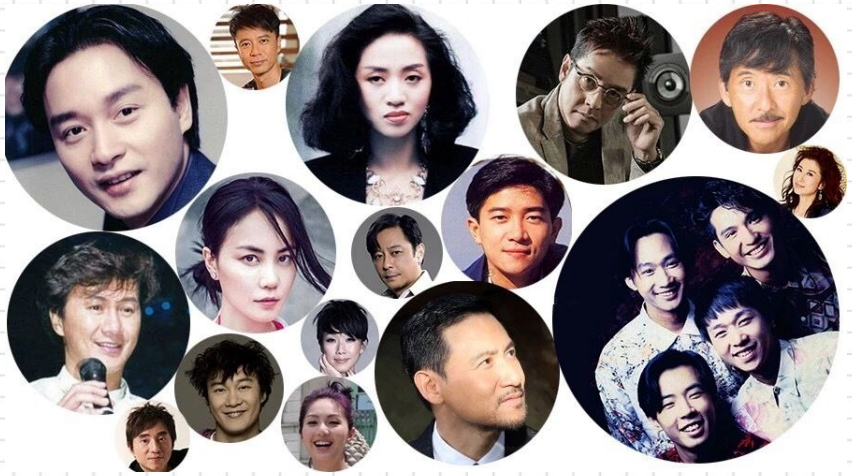

Pop and Hip Hop Music

(1980 - 2015)

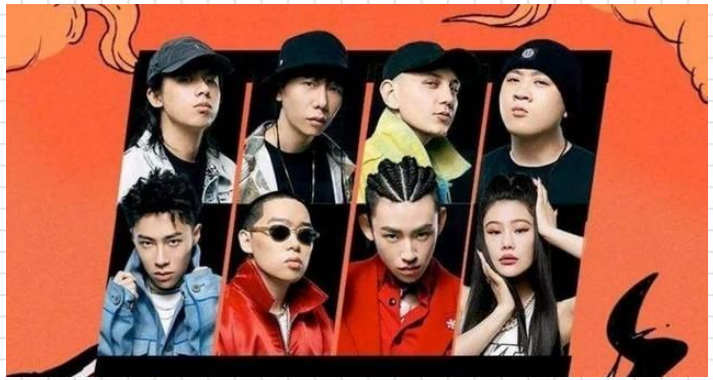

Pop / Rap Music

(2010-2020)

SLIDESMANIA.COM - Jennifer Leban & Omar López

For students

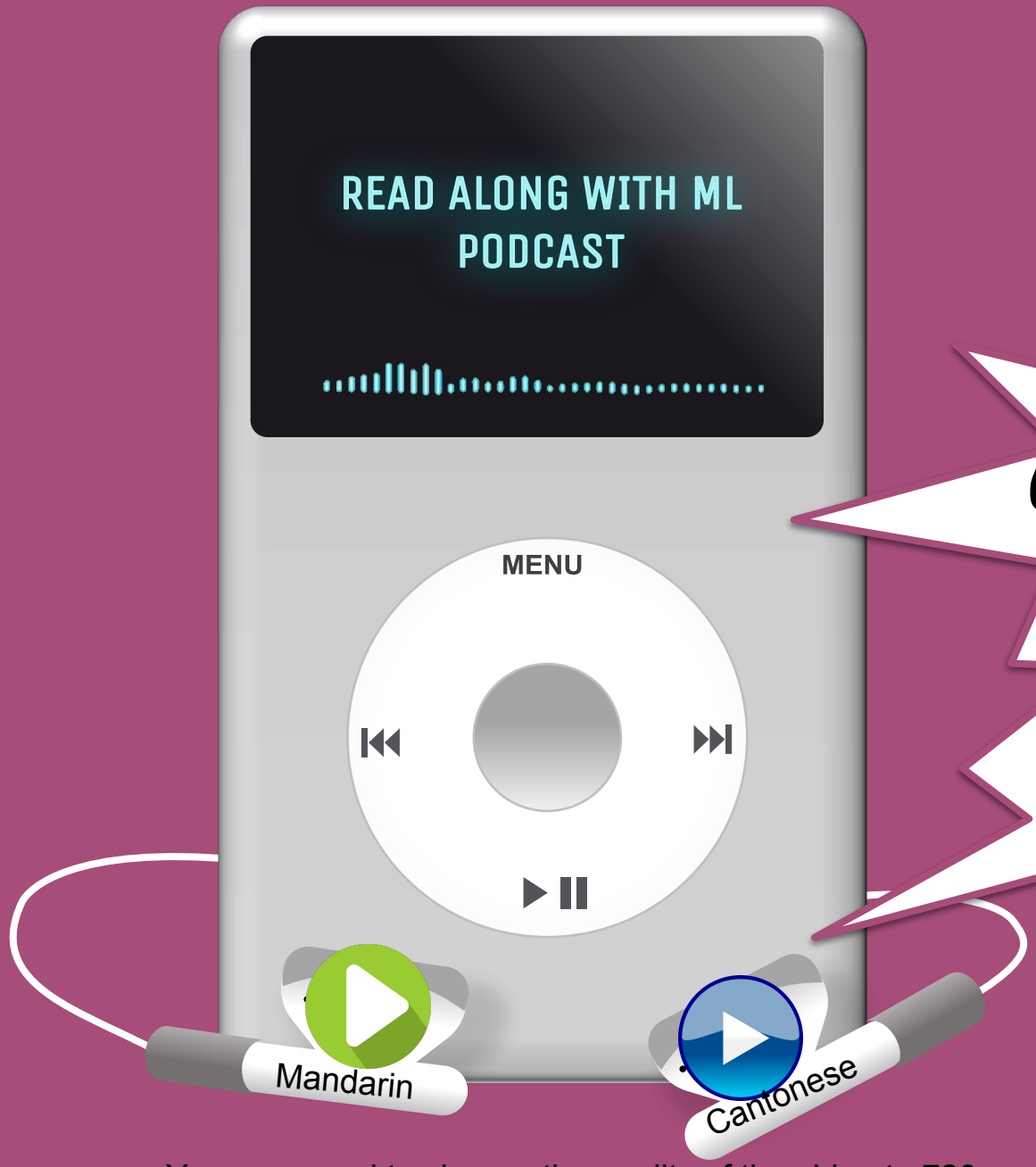

Click on the play buttons to listen to "The Marae Visit"

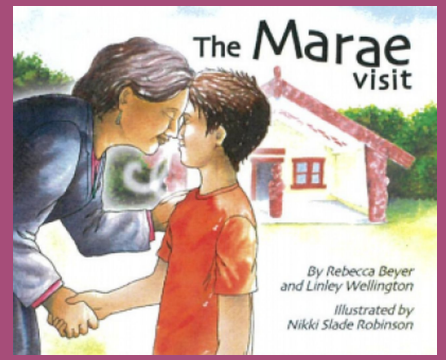

Students: click here for the PDF file for the book

You may need to change the quality of the video to 720p

SLIDESMANIA.COM

NZ Wushu Martial Arts

For students

Elementary level - First, Hand, Hook and basic stance in Martial Arts

Note: you may want to have your own Background Music when practising

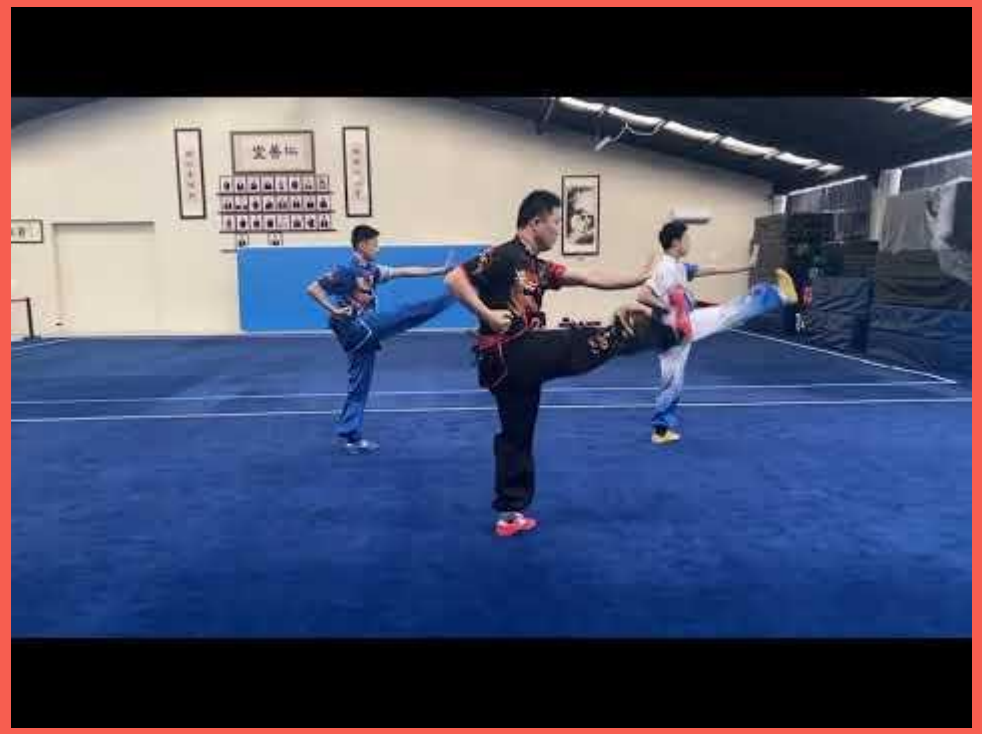

SLIDESMANIA.COM

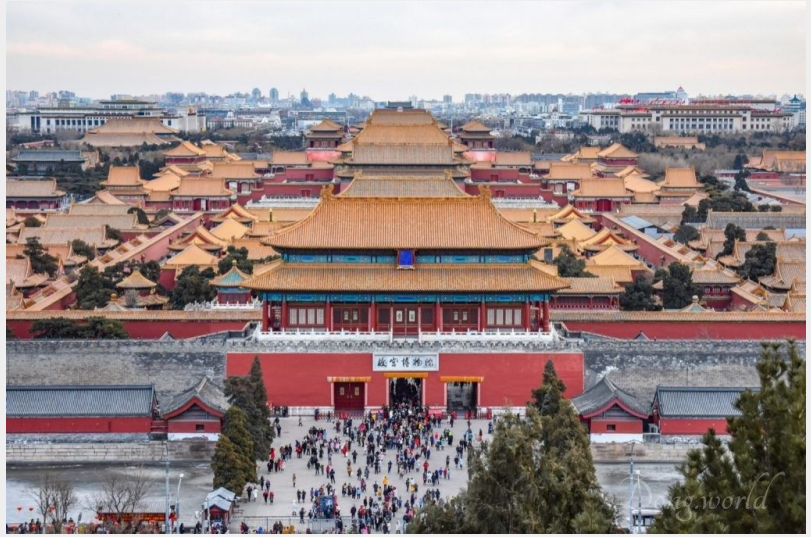

Forbidden City click to read about it!

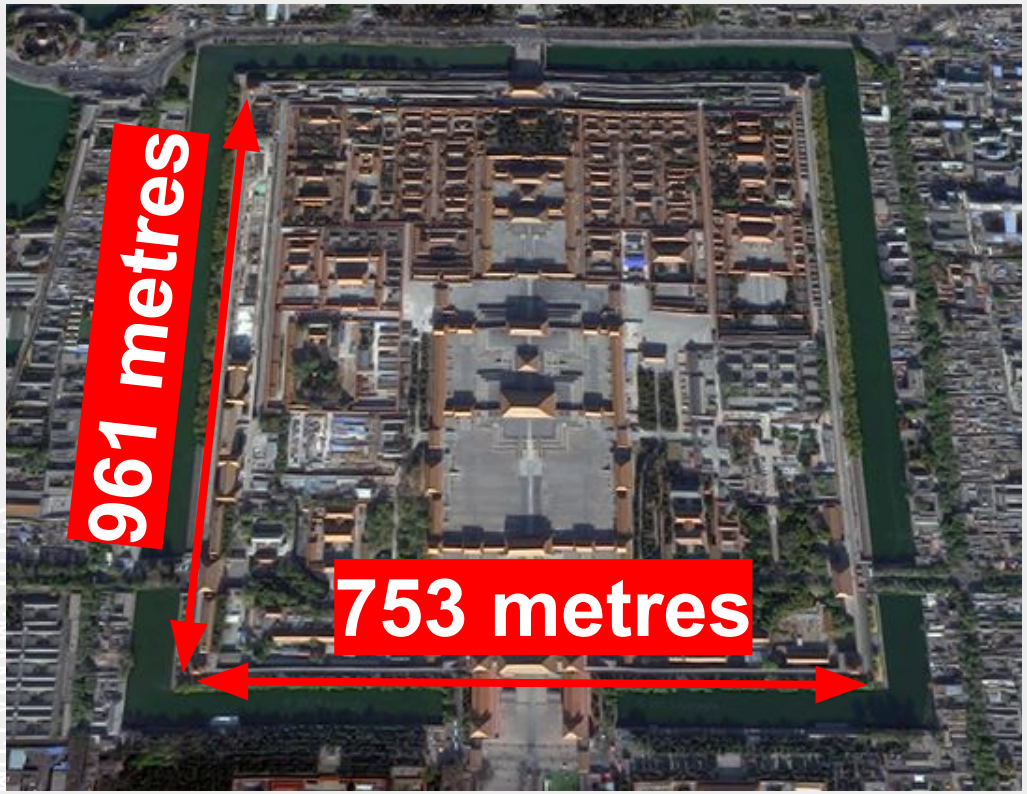

1. **Find the total perimeter** of the Forbidden City. Measurements are on the image.

2. **Round the numbers 961 and 753**
   To the closest tens: ___ & ___
   To the closest hundreds or thousands:
   ___ & ____

3. Using your rounded numbers, OR the *actual* measurement numbers, **work out the area** of the Forbidden City.

video help for working out Area & Perimeter

SLIDESMANIA.COM

How long is the Great Wall of China?

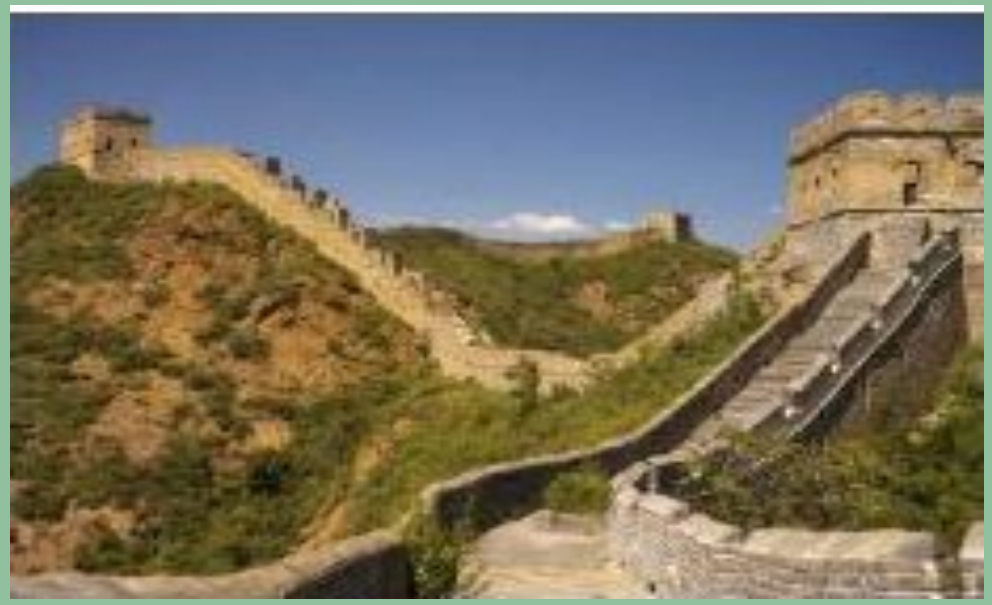

This photograph shows a section of the Great Wall of China, which was built during the Ming Dynasty. This section measures 8,851.8km long. It has 723 beacon towers, 7,062 lookout towers and 3,357 wall platforms.

1. If there was one person posted at every beacon tower, lookout tower and wall platform how many people would be needed?

2. Use the total calculated from question 1 to help with the following. If there was only one guard for every two towers and platforms, how many guards would be needed in all?

3. The Ming Dynasty section is only one part of the Great Wall. What would the length of the wall be if it turns out that this section is only half of the total length?

(Don't forget to show your working for each question)

SLIDESMANIA.COM

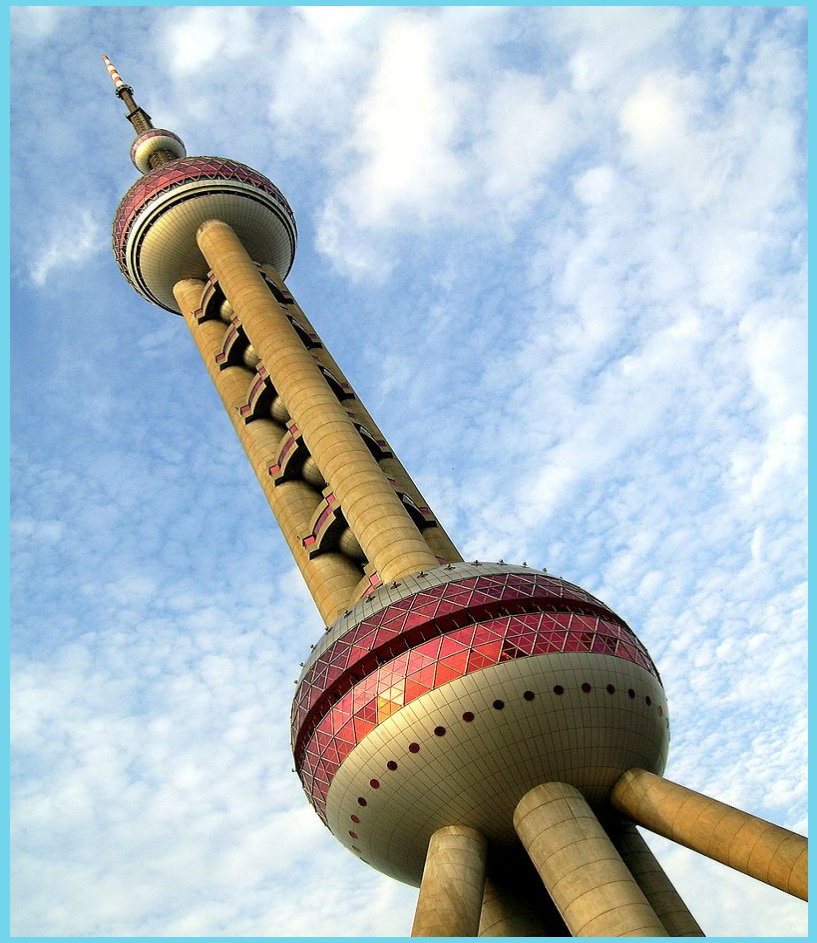

ORIENTAL PEARL TOWER

Oriental Pearl Tower is a T.V tower in Shanghai. It is one of the tallest towers in China with the highest point being 468m from the ground

1. The sightseeing floor of the tower is 263m from the ground. If you were on this floor, how far would you be from the highest point?

2. If you were half way up the tower how far from the ground would you be?

3. New Zealand's largest building the Sky Tower is 328m tall, how much taller is the Pearl?

SLIDESMANIA.COM

Great Wall of China STEAM Challenge

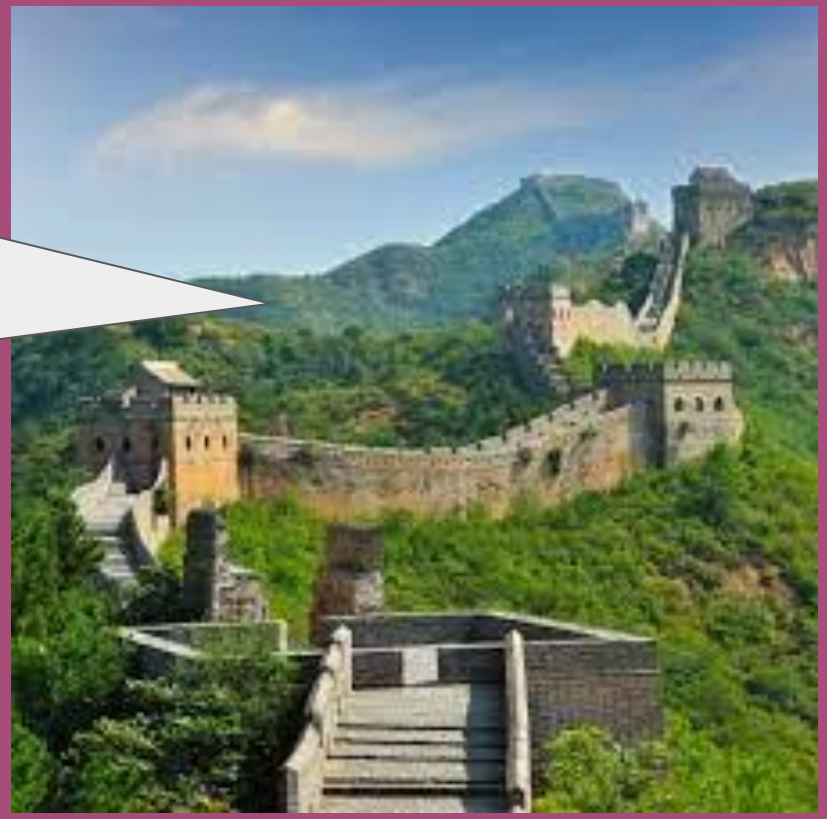

Winners announced @ 12pm Friday 1 October

The Great Wall of China is one of the greatest sights in the world — **the longest wall in the world**, an awe-inspiring feat of ancient defensive architecture. Its winding path over rugged country and steep mountains takes in some great scenery.

You will design and engineer a 'Great Wall' using equipment you have found from around your house.

It must be able to stand by itself. Measure it. How tall is your wall? How long is your wall?

Send your photos or video to Miss Li mli@fps.school.nz

by

WEDNESDAY 29 September @ 3pm

SLIDESMANIA.COM

Recipes

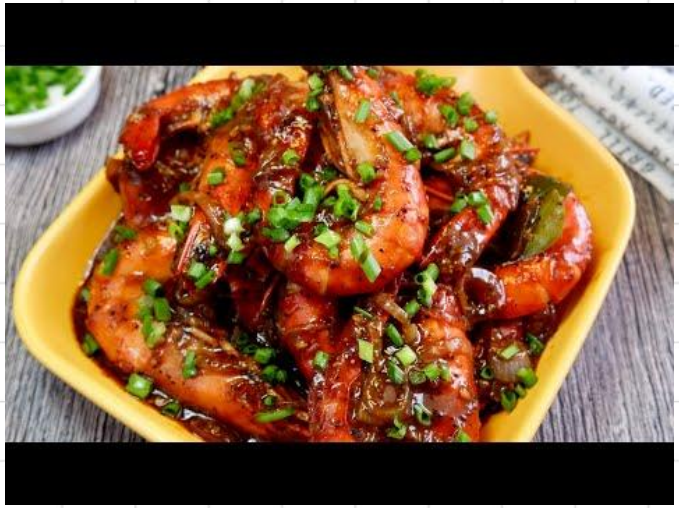

Black Pepper Prawn

（黑椒虾 hei jiao xia）

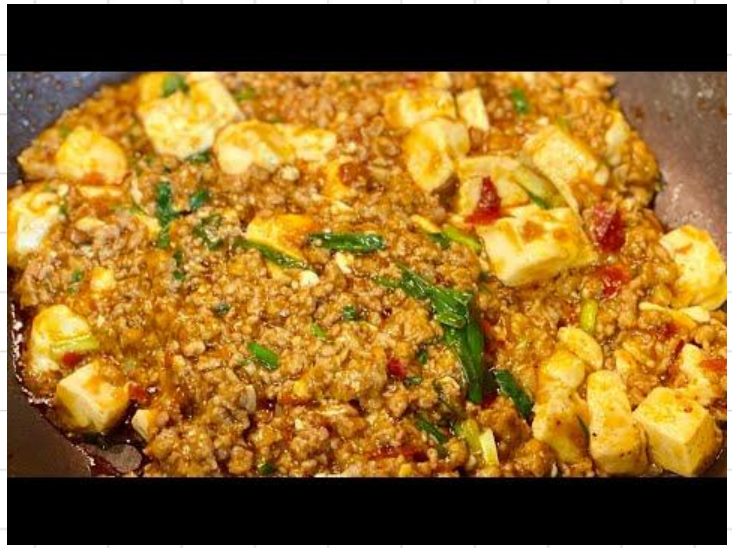

Mapo Tofu

（麻婆豆腐 ma po dou fu）

What is your preferred dish between these two? List the ingredients you need for your chosen dish. Challenge: make this at home and share your end product with your teacher/friend virtually.

SLIDESMANIA.COM - Jennifer Leban & Omar López

Chinese Zodiac

R	A	T	A	D	B	C	P	D	E
F	H	I	O	G	H	J	I	K	L
M	N	G	X	I	O	P	G	Q	N
R	T	E	T	S	U	V	W	Y	O
H	O	R	S	E	Z	T	A	O	G
X	E	K	A	N	S	A	B	C	A
D	F	E	G	B	H	I	J	K	R
L	M	N	O	P	B	Q	R	S	D
M	O	N	K	E	Y	I	T	U	V
W	X	Y	R	O	O	S	T	E	R

RAT
OX
TIGER
RABBIT
DRAGON
SNAKE
HORSE
GOAT
MONKEY
ROOSTER
DOG
PIG

Move the red lines to cover the letters in the grid. Drag one end of the line to change direction or extend.

SLIDESMANIA.COM

Colours matching game

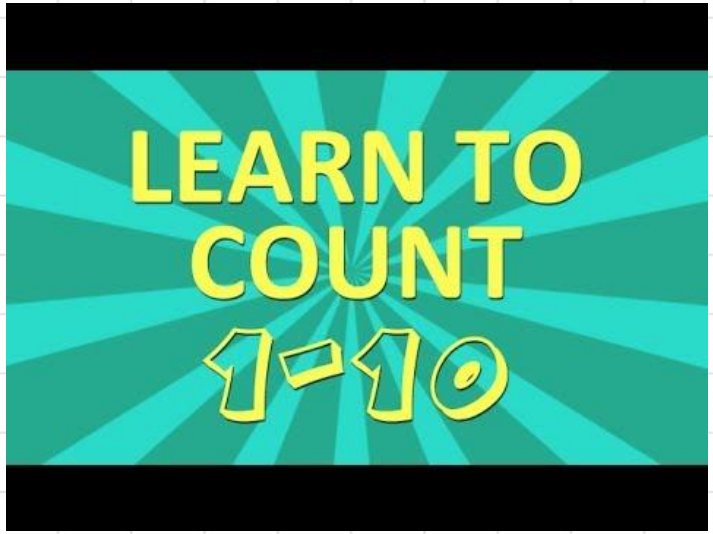

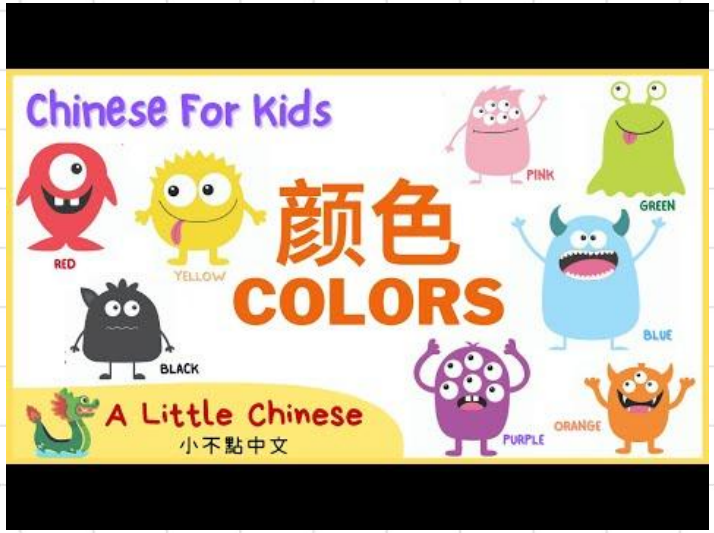

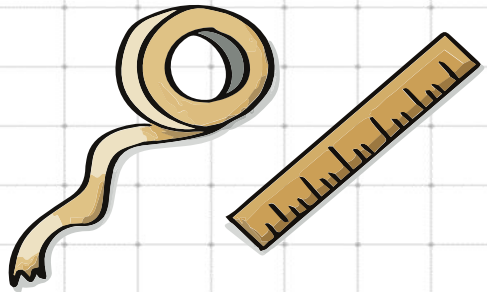

Numbers matching game

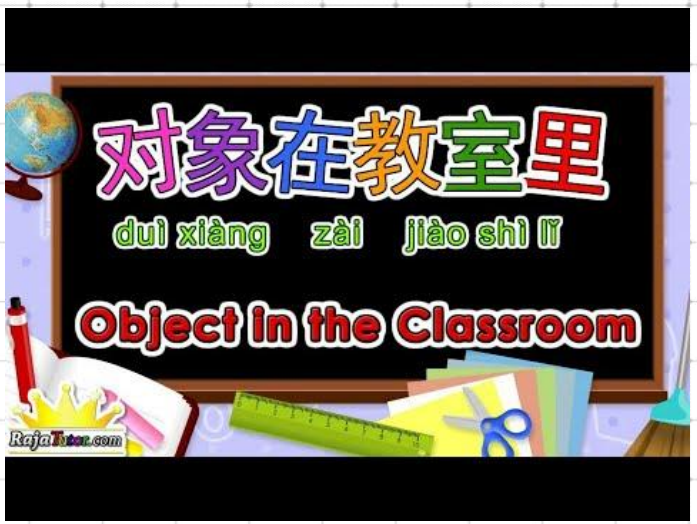

Classroom objects matching

Memory matching games

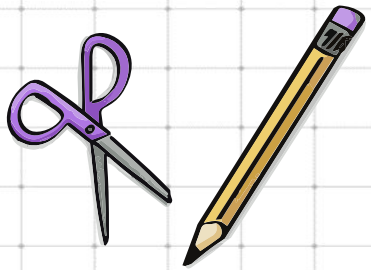

Watch the videos to help you learn the words. Then click the blue link to play the games

SLIDESMANIA.COM - Jennifer Leban & Omar López

Dance Competition – A challenge for all

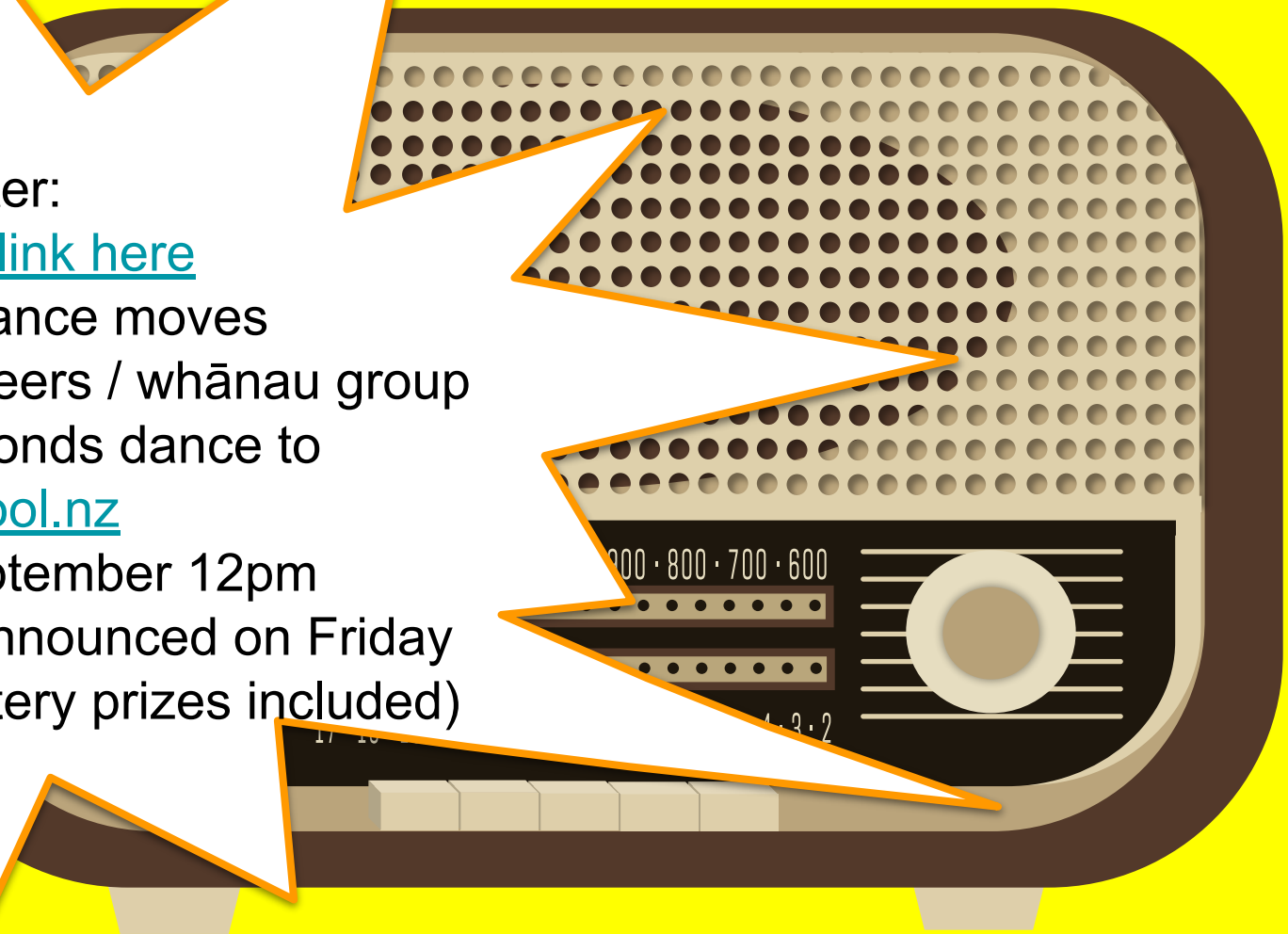

How to enter:

1. Click on the link here
2. Practise your dance moves
3. Record yourself / your peers / whānau group
4. Send your 30 seconds dance to mli@fps.school.nz by Thursday 30th September 12pm
5. Three winners will be announced on Friday 1st October 12pm (mystery prizes included)

SLIDESMANIA.COM