Maths Warm-Up

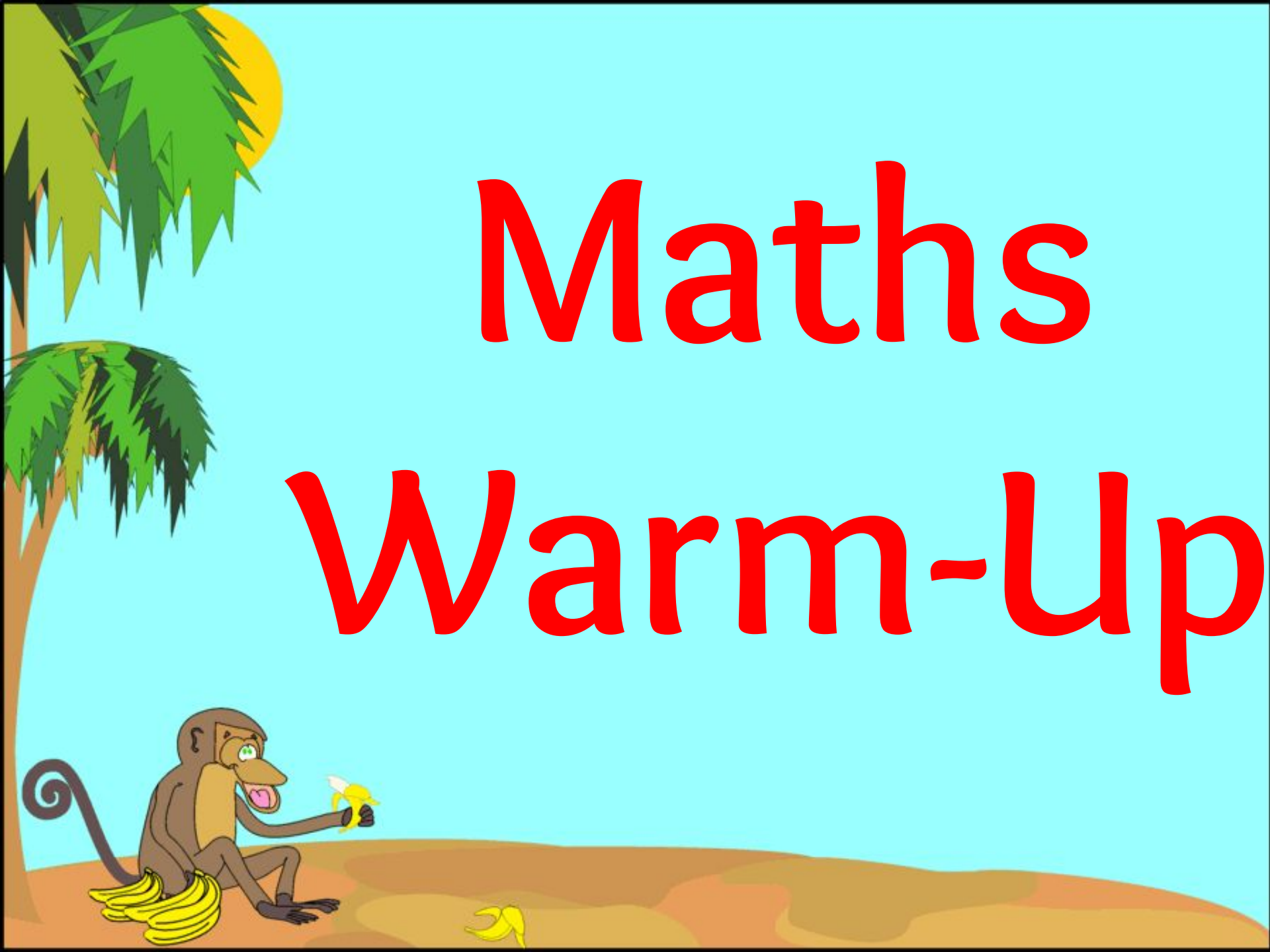

Count to 50

Start from 20

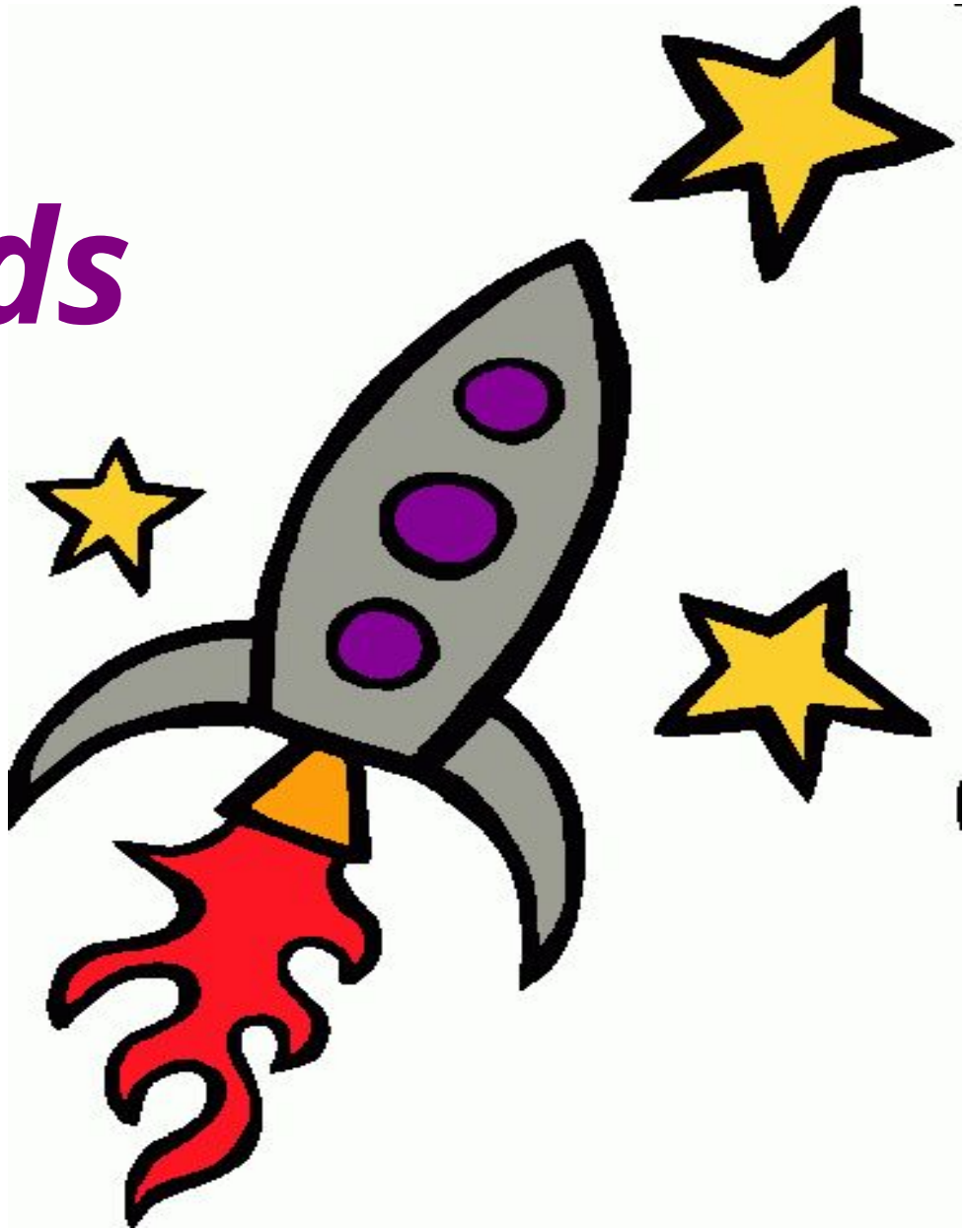

Count backwards from 20 to 0.

Now practise writing numbers

Six
Nine
Five
Two

10

5

22

0

41

17

12

18

Teen Numbers

Numbers in the teens start with 1

https://youtu.be/1W5aYi3lkho

11

13

16

12

15

19

17

14

18

55

14

Numbers
in Words

1 2 3 4 5 6 7 8 9 0

three

3

six

6

one

1

five

5

two

2

ten

10

eight

8

zero

0

seven

7

nine

9

Count forwards and backwards by 5's!

1	2	3	4	5	6	7	8	9	10
11	12	13	14	15	16	17	18	19	20
21	22	23	24	25	26	27	28	29	30
31	32	33	34	35	36	37	38	39	40
41	42	43	44	45	46	47	48	49	50
51	52	53	54	55	56	57	58	59	60
61	62	63	64	65	66	67	68	69	70
71	72	73	74	75	76	77	78	79	80
81	82	83	84	85	86	87	88	89	90
91	92	93	94	95	96	97	98	99	100

Skip Count by 2's

Count by 2's!!

1	2	3	4	5	6	7	8	9	10
11	12	13	14	15	16	17	18	19	20
21	22	23	24	25	26	27	28	29	30
31	32	33	34	35	36	37	38	39	40
41	42	43	44	45	46	47	48	49	50
51	52	53	54	55	56	57	58	59	60
61	62	63	64	65	66	67	68	69	70
71	72	73	74	75	76	77	78	79	80
81	82	83	84	85	86	87	88	89	90
91	92	93	94	95	96	97	98	99	100

Count by 10's

http://www.youtube.com/watch?v=uYRTtwZGwj8

Count by 10's – forwards & backwards!

1	2	3	4	5	6	7	8	9	10
11	12	13	14	15	16	17	18	19	20
21	22	23	24	25	26	27	28	29	30
31	32	33	34	35	36	37	38	39	40
41	42	43	44	45	46	47	48	49	50
51	52	53	54	55	56	57	58	59	60
61	62	63	64	65	66	67	68	69	70
71	72	73	74	75	76	77	78	79	80
81	82	83	84	85	86	87	88	89	90
91	92	93	94	95	96	97	98	99	100

Count by 10's starting from 4!

1	2	3	4	5	6	7	8	9	10
11	12	13	14	15	16	17	18	19	20
21	22	23	24	25	26	27	28	29	30
31	32	33	34	35	36	37	38	39	40
41	42	43	44	45	46	47	48	49	50
51	52	53	54	55	56	57	58	59	60
61	62	63	64	65	66	67	68	69	70
71	72	73	74	75	76	77	78	79	80
81	82	83	84	85	86	87	88	89	90
91	92	93	94	95	96	97	98	99	100

SUBITISING

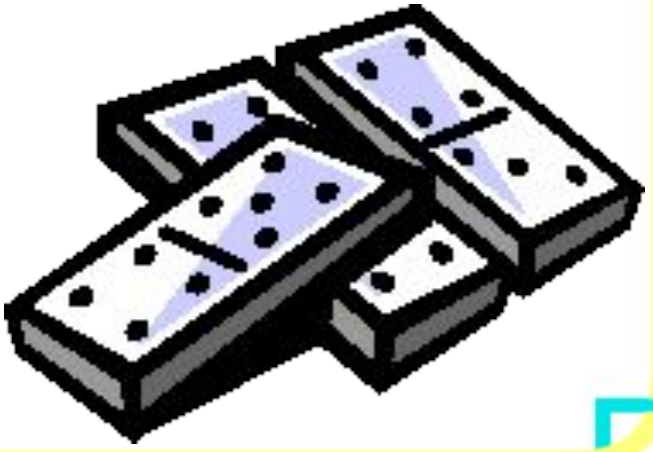

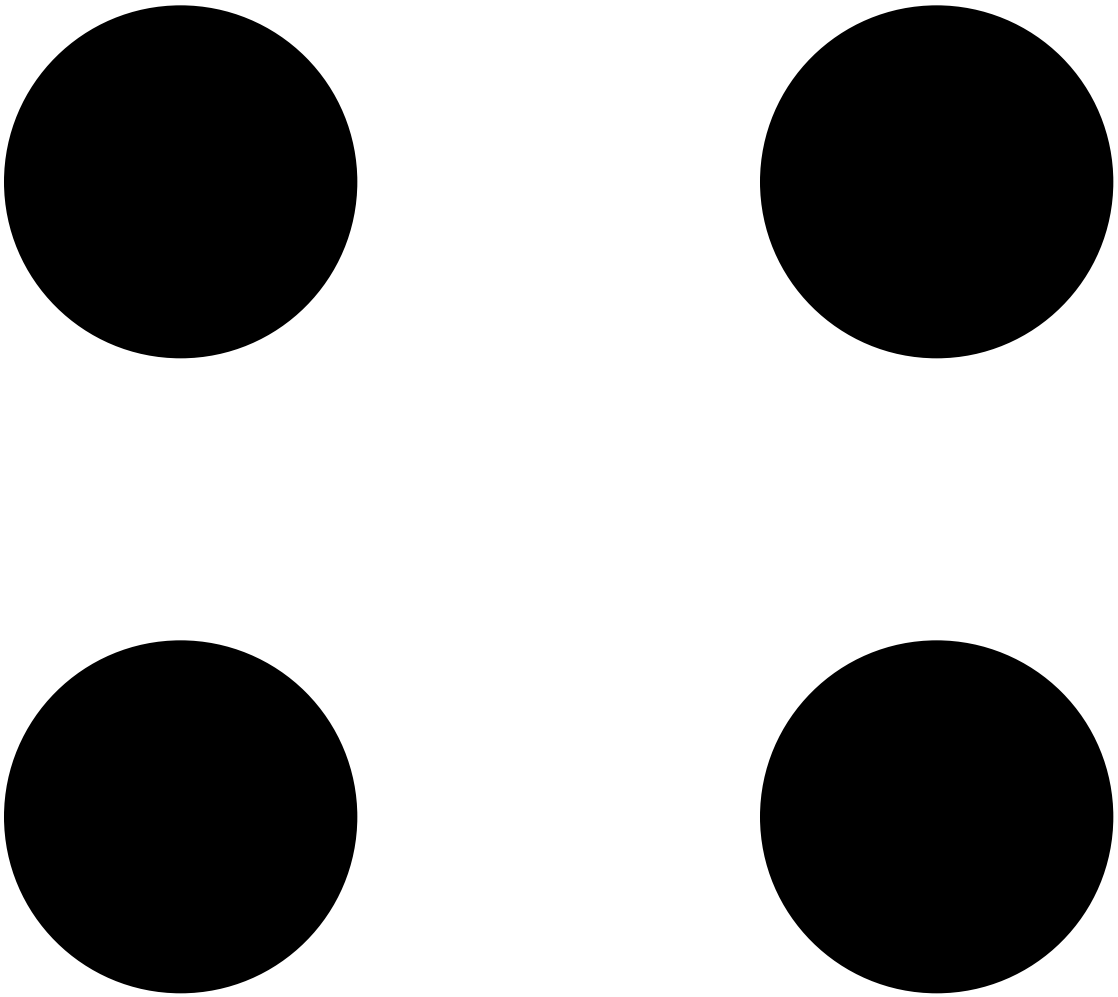

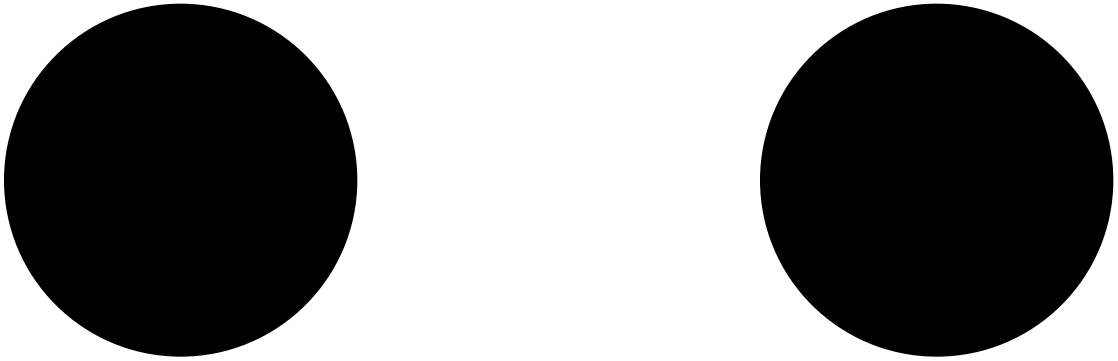

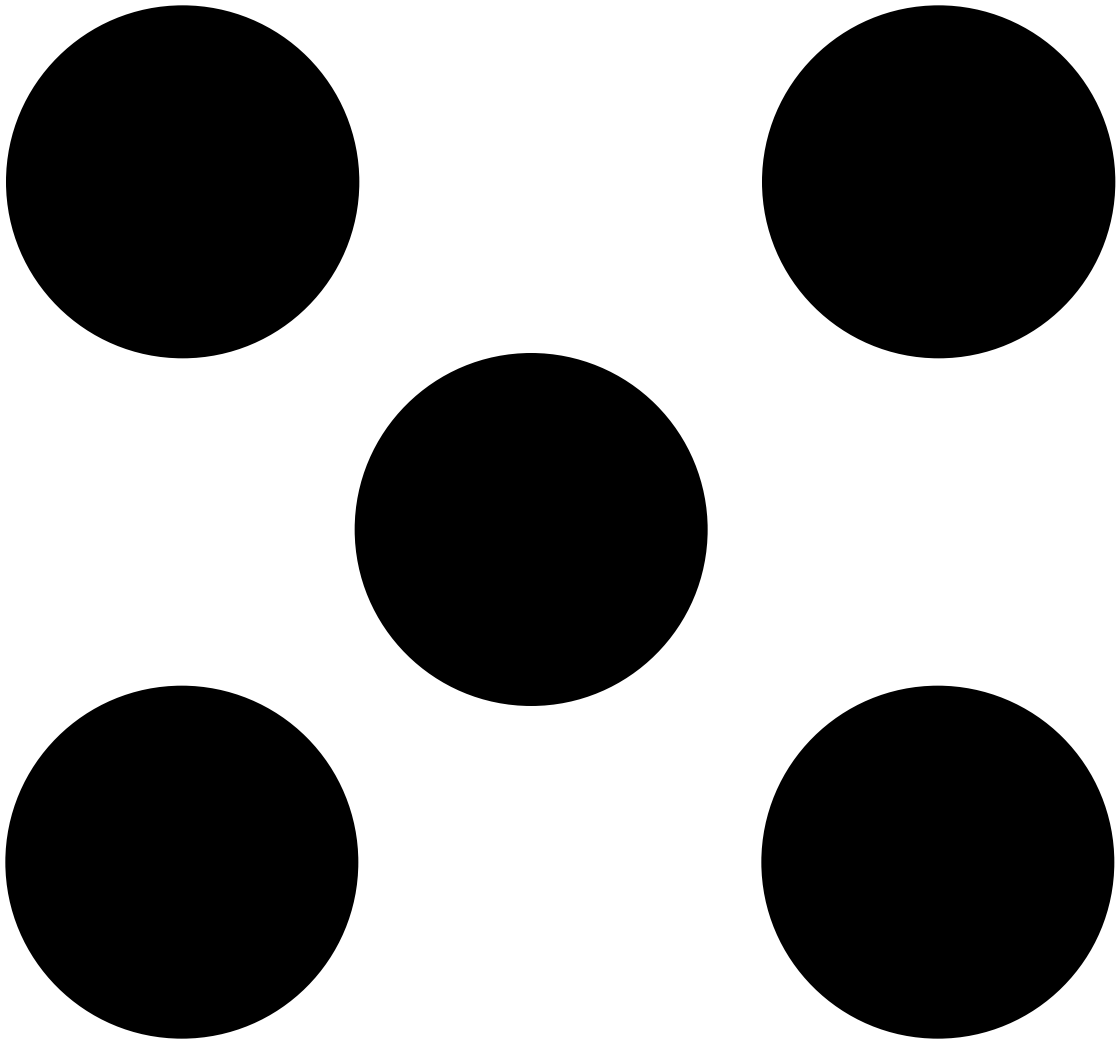

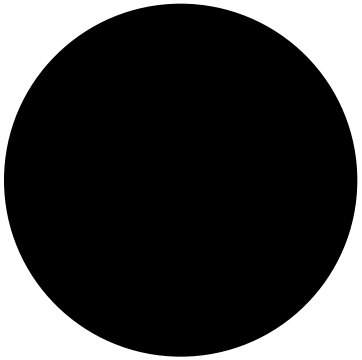

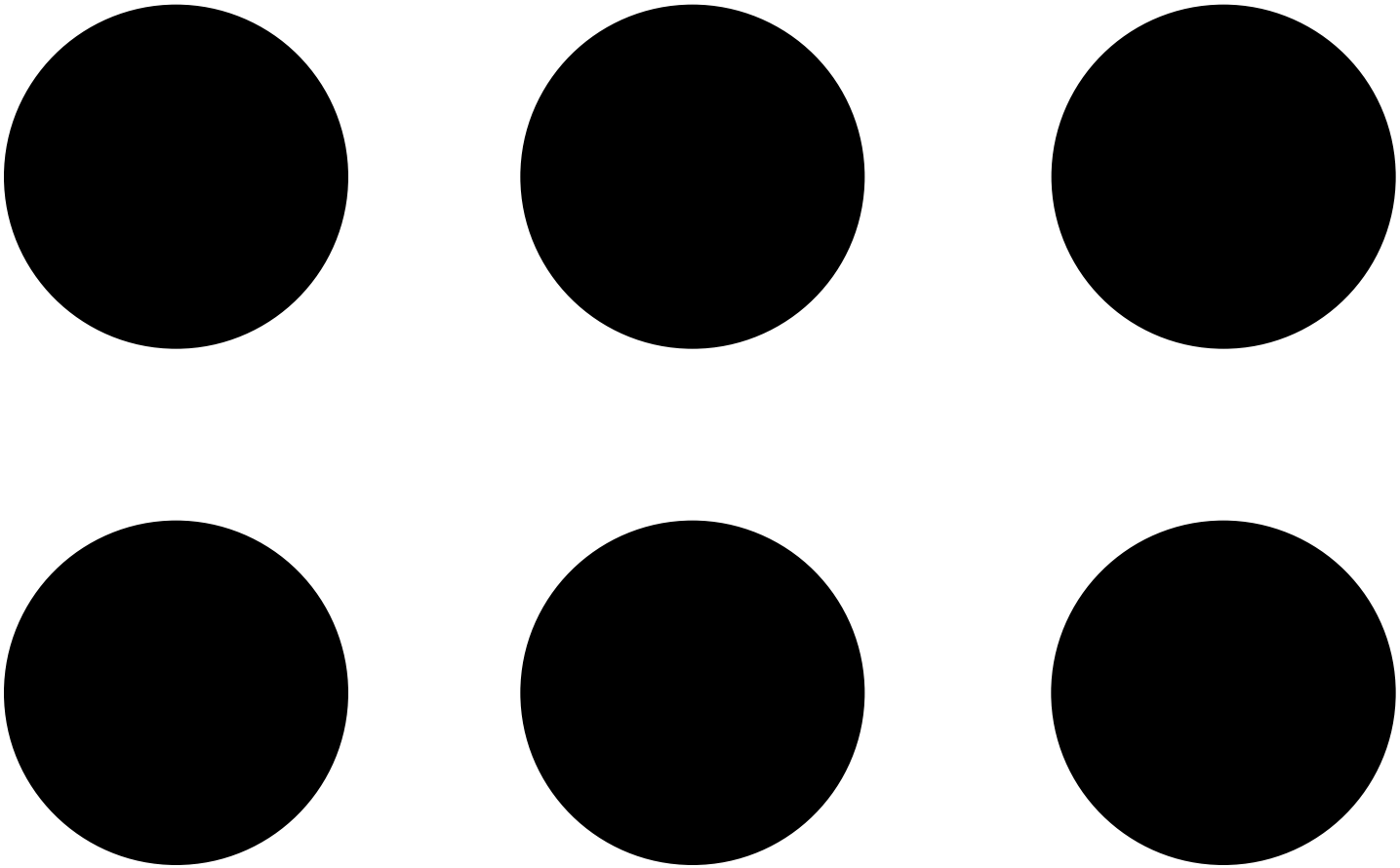

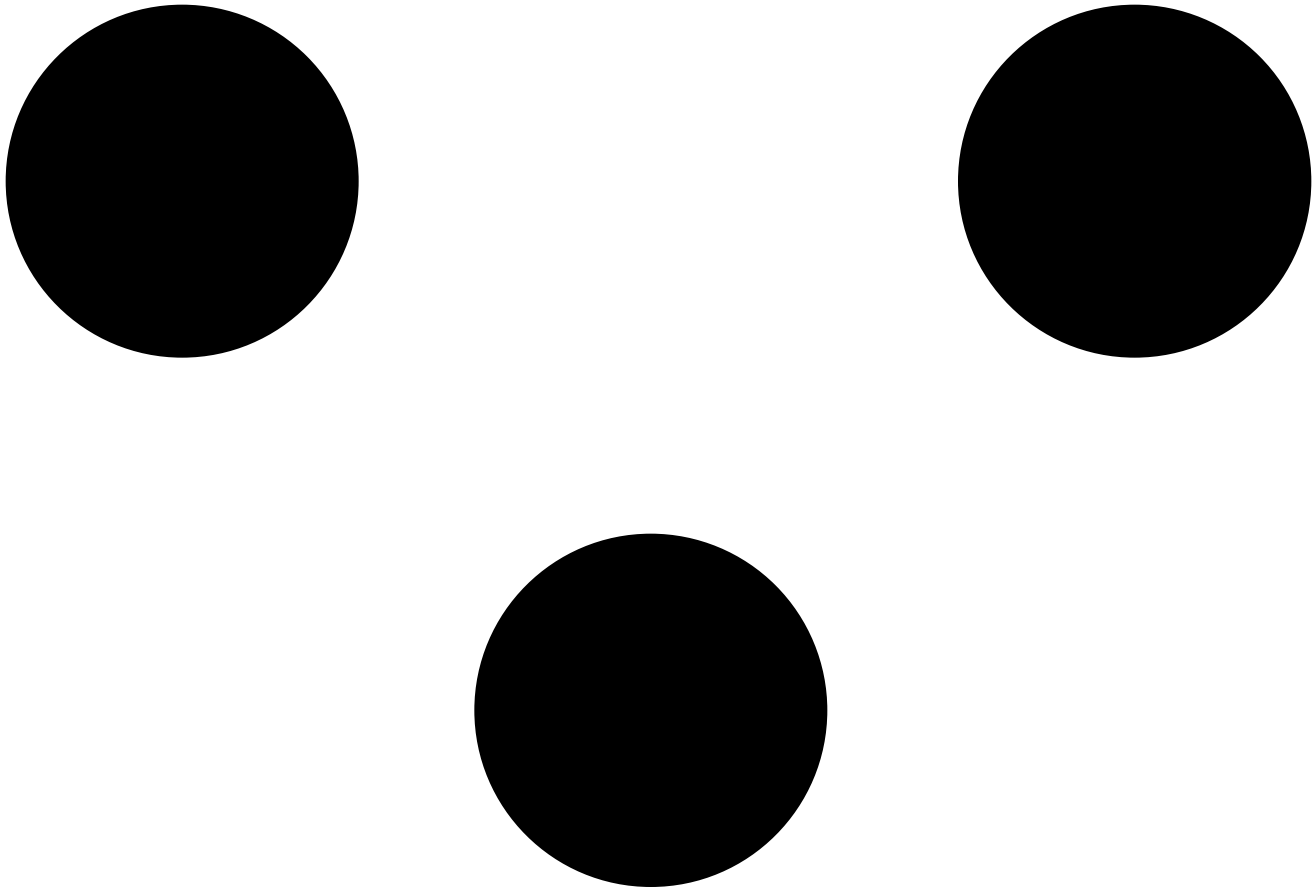

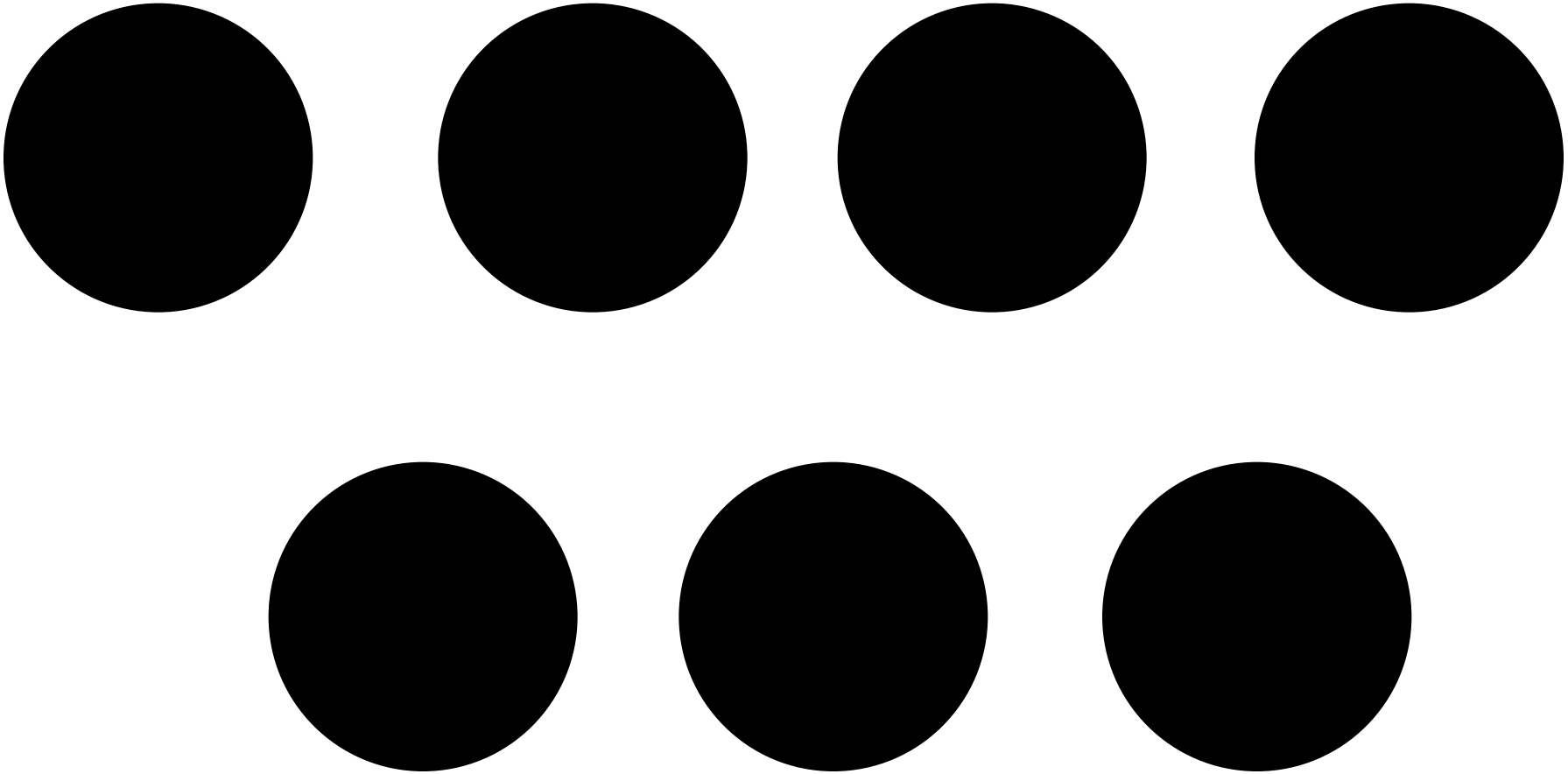

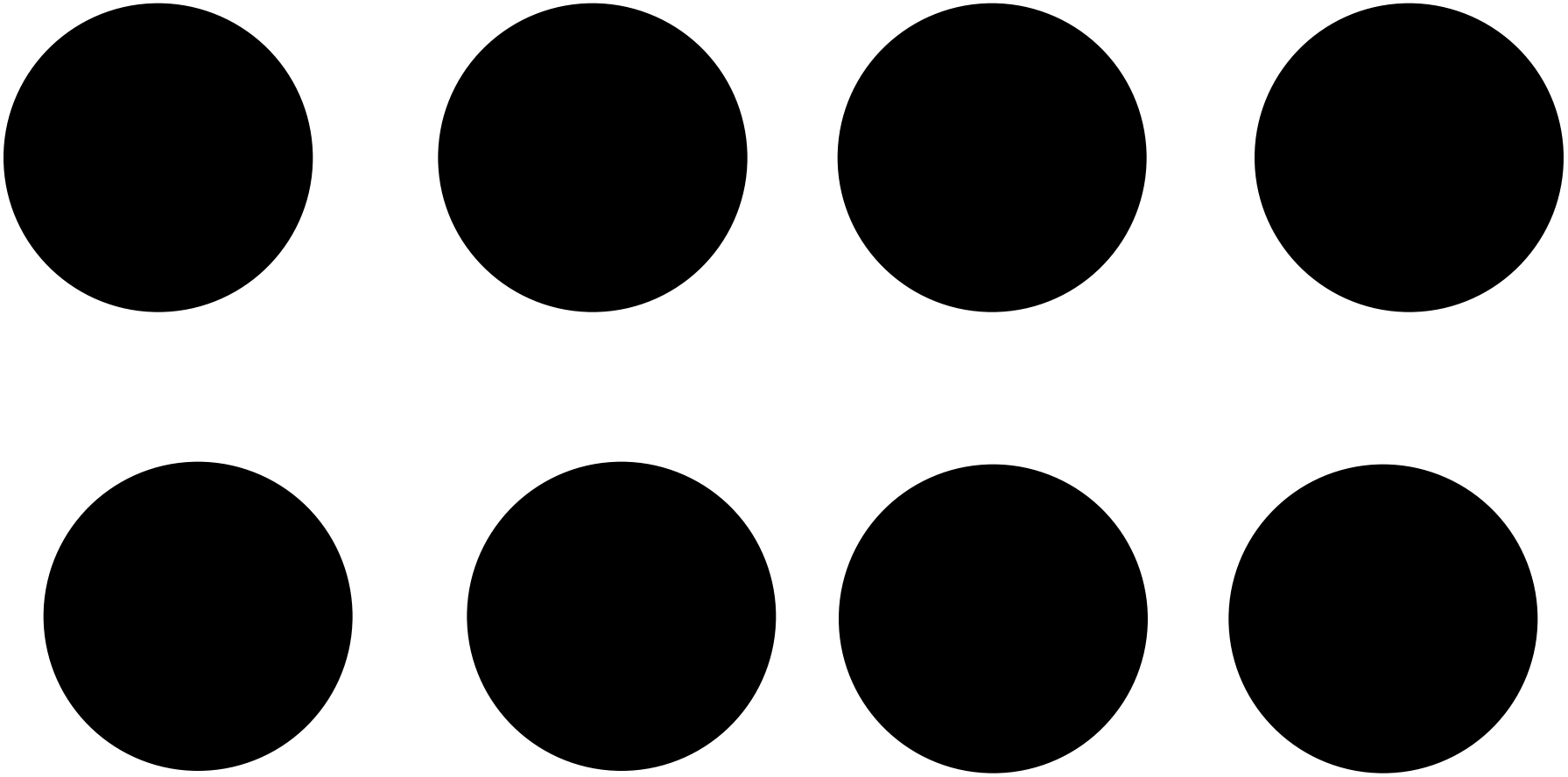

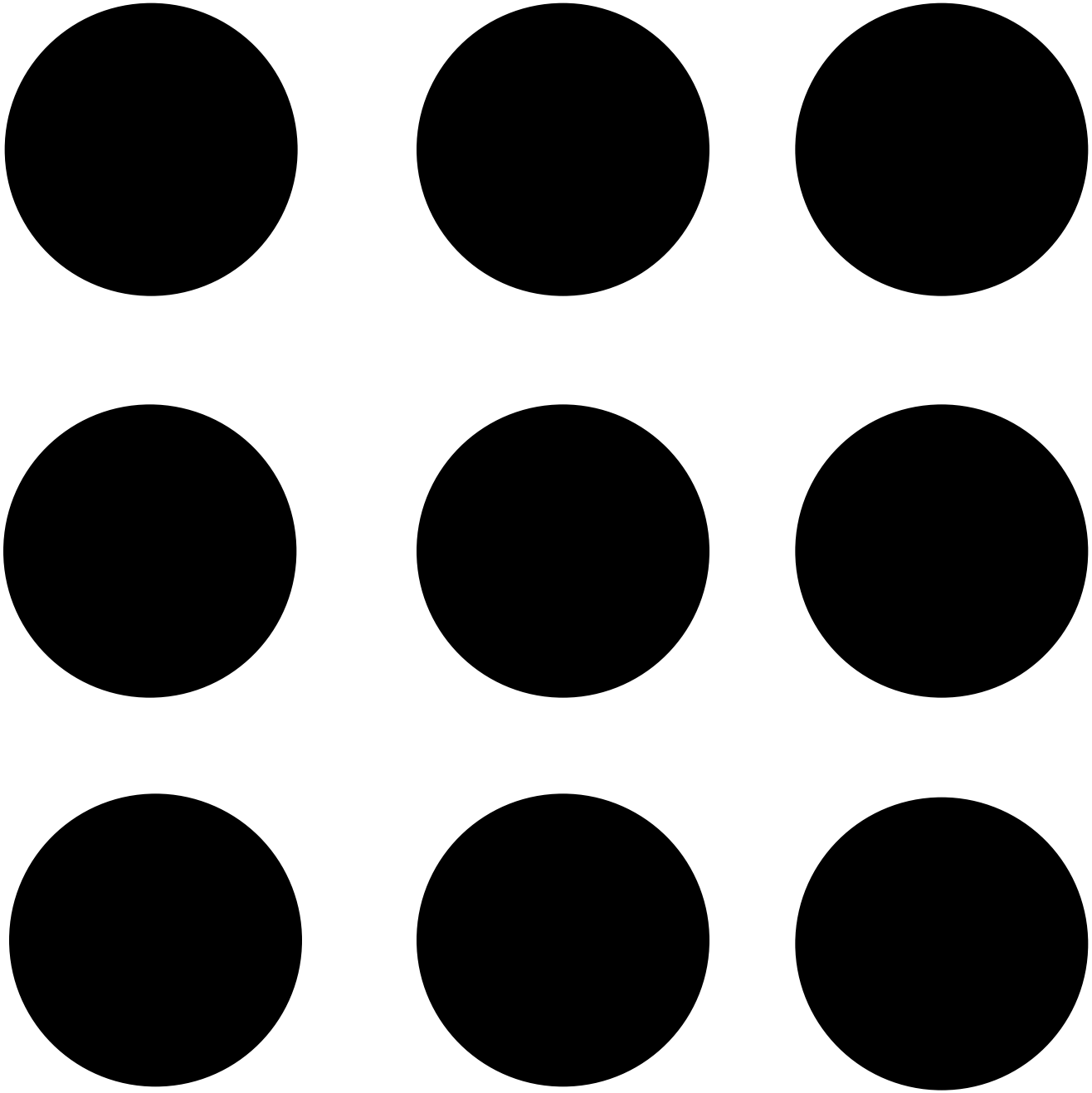

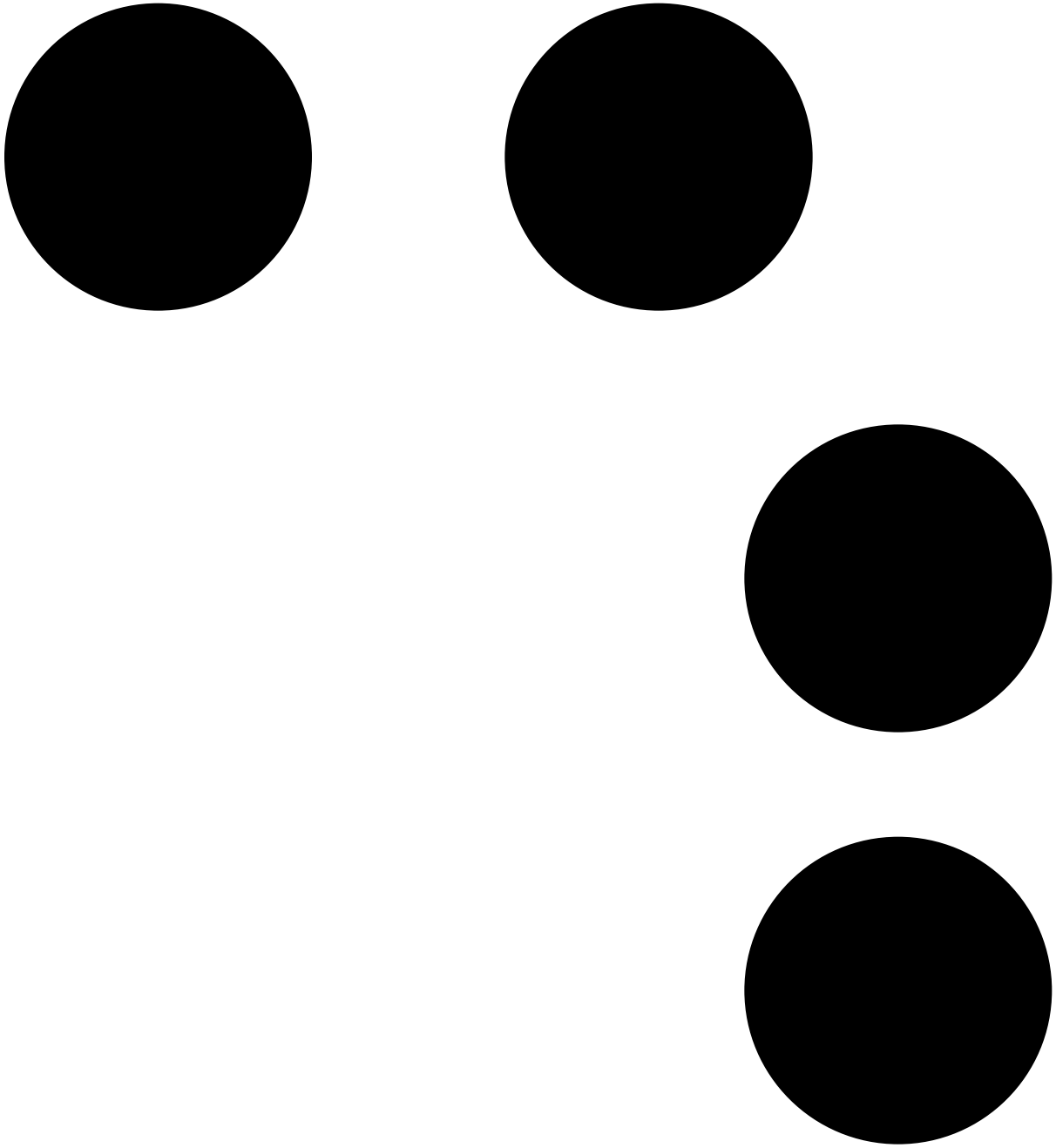

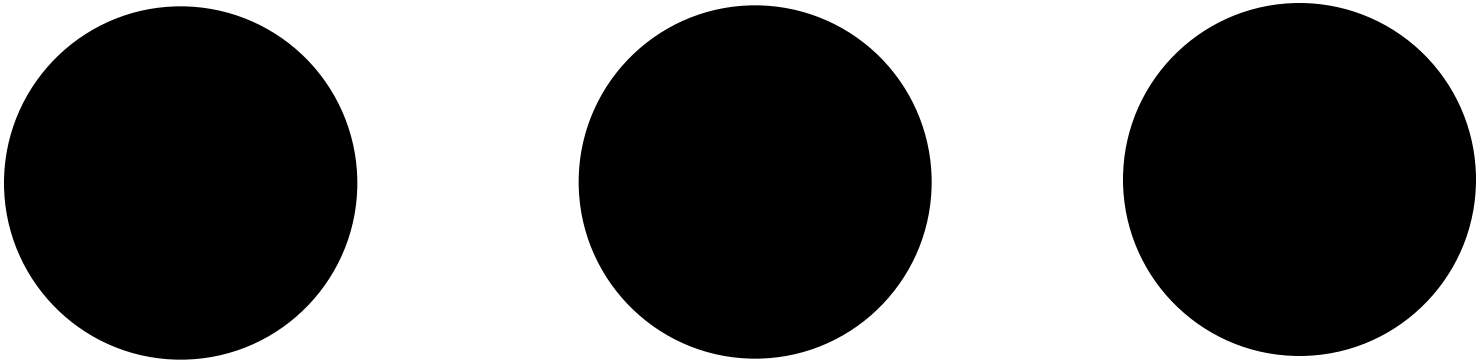

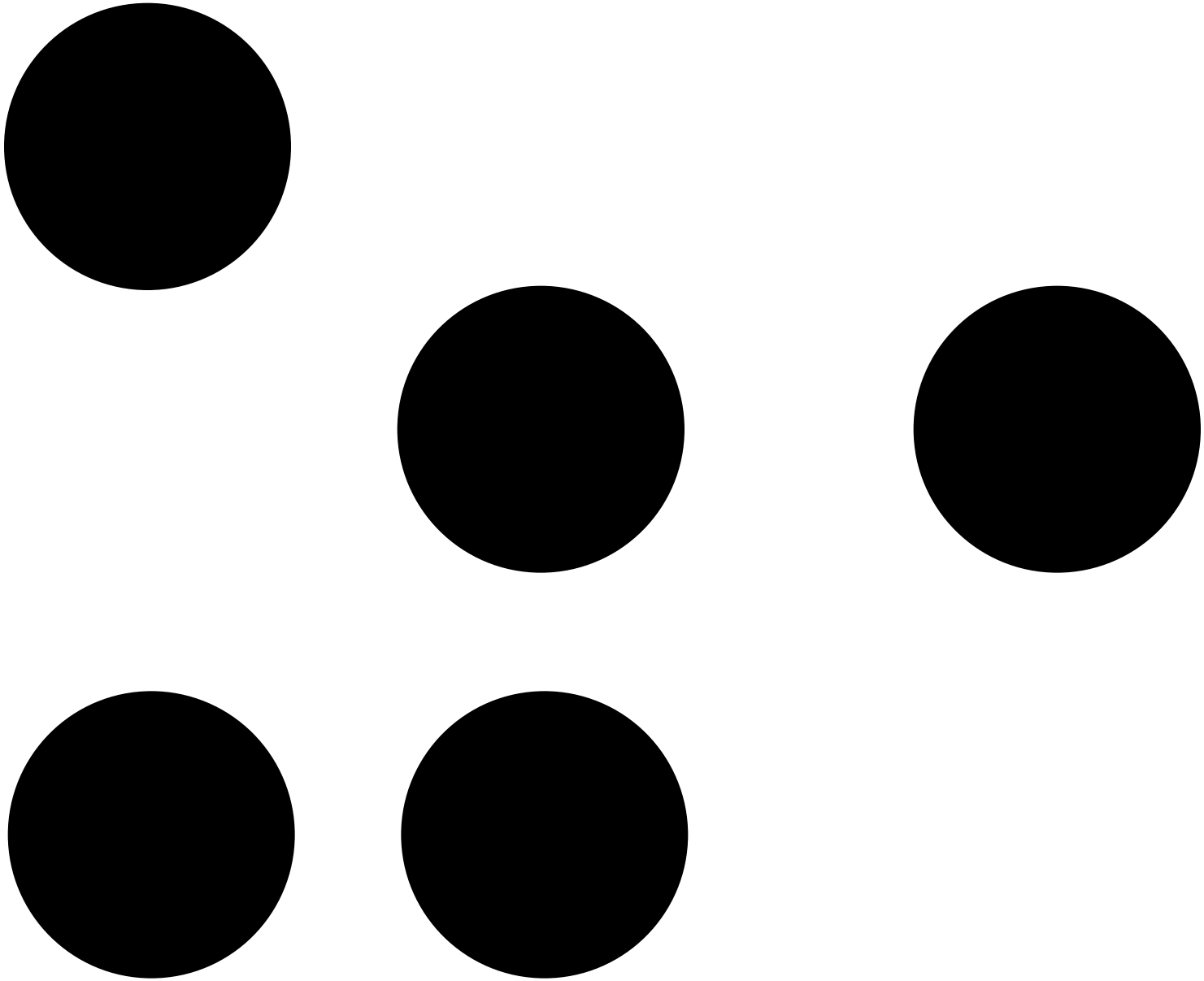

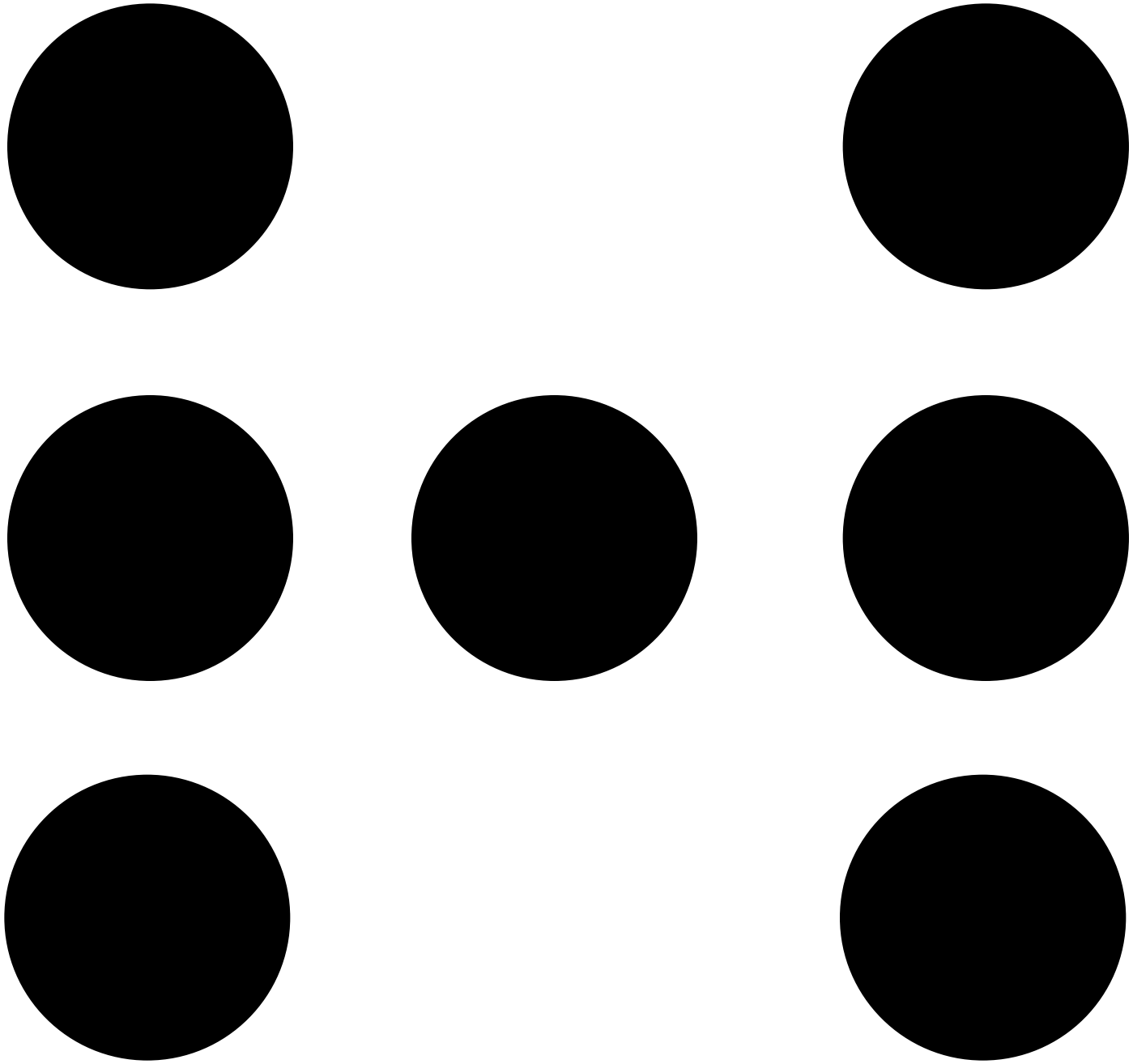

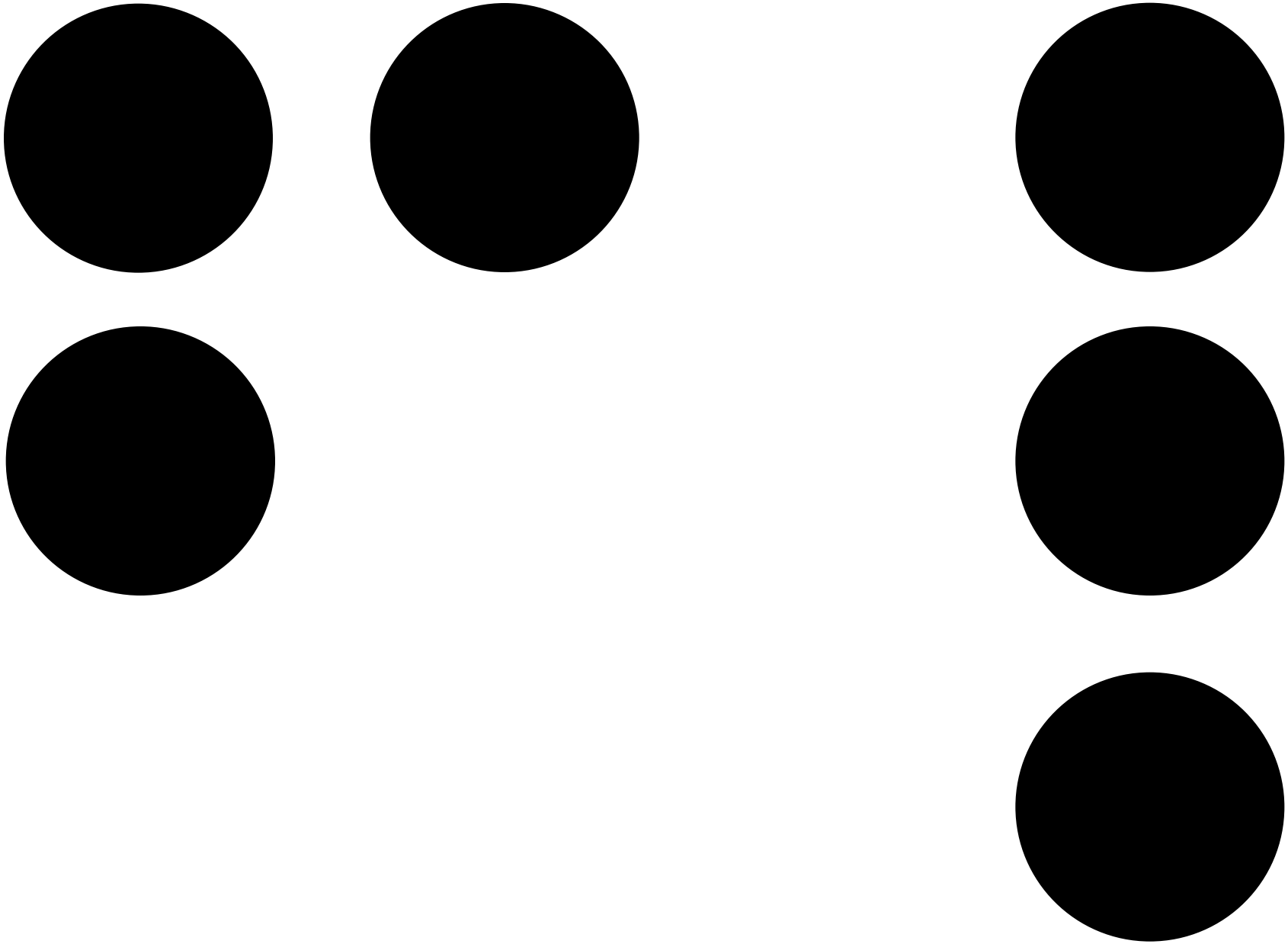

Before and After

www.shutterstock.com · 11715271

What number comes before 7?

0	1	2	3	4	5	6	7	8	9	10

What number comes before 1?

0	1	2	3	4	5	6	7	8	9	10

What number comes before 3?

0	1	2	3	4	5	6	7	8	9	10

What number comes before 17?

0	1	2	3	4	5	6	7	8	9	10
11	12	13	14	15	16	17	18	19	20	

What number comes before 11?

0	1	2	3	4	5	6	7	8	9	10
11	12	13	14	15	16	17	18	19	20	

What number comes after 7?

0	1	2	3	4	5	6	7	8	9	10

What number comes after 1?

0	1	2	3	4	5	6	7	8	9	10

What number comes after 3?

0	1	2	3	4	5	6	7	8	9	10

What number comes after 17?

0	1	2	3	4	5	6	7	8	9	10

11	12	13	14	15	16	17	18	19	20

What number comes after 11?

0	1	2	3	4	5	6	7	8	9	10

11	12	13	14	15	16	17	18	19	20

What number is one more than 7?

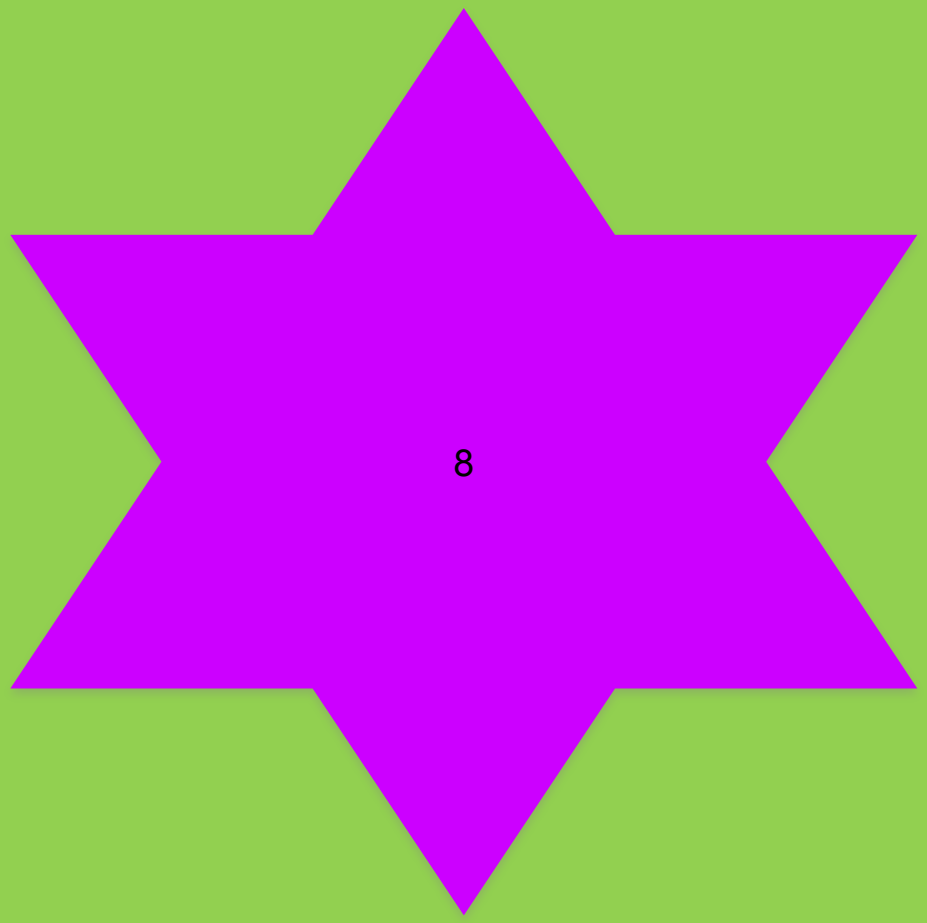

What number is one more than 2?

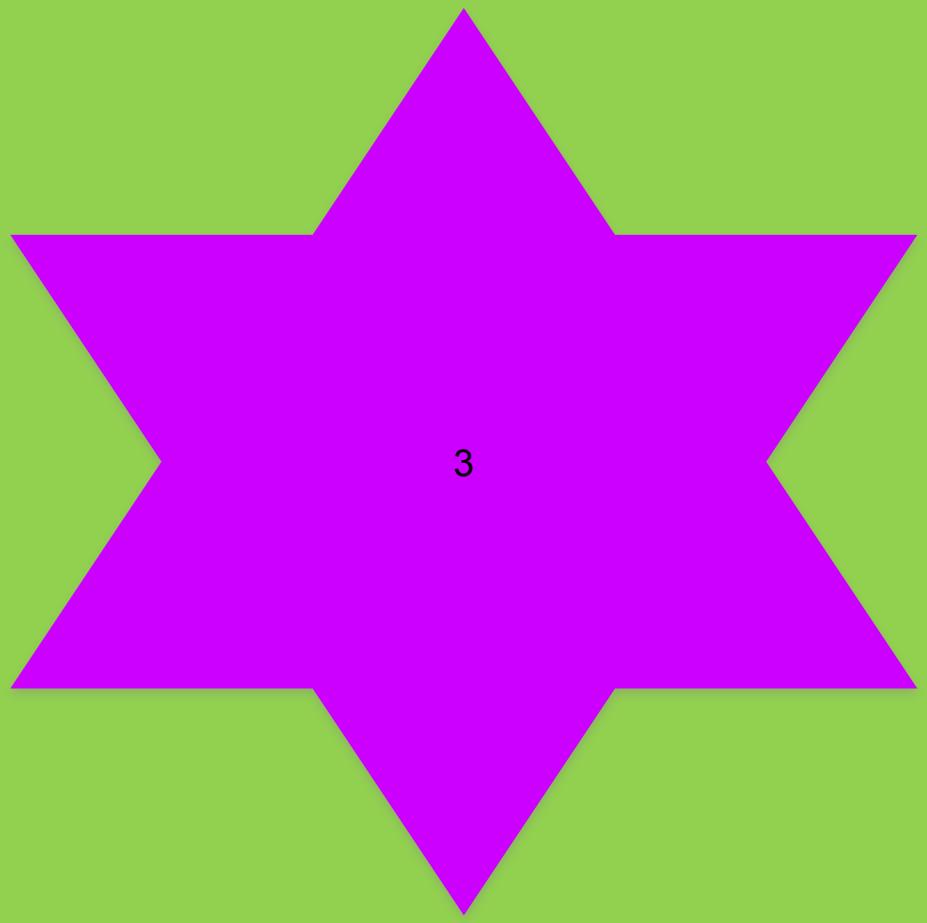

What number is one more than 1?

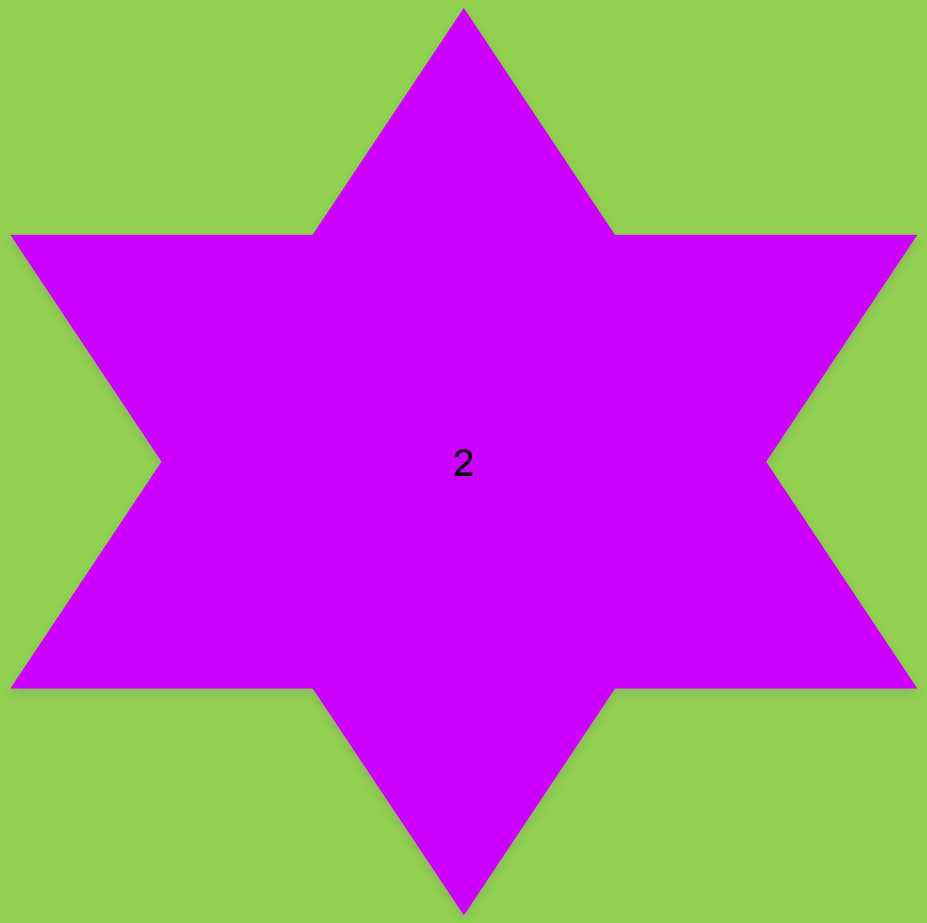

SHAPES

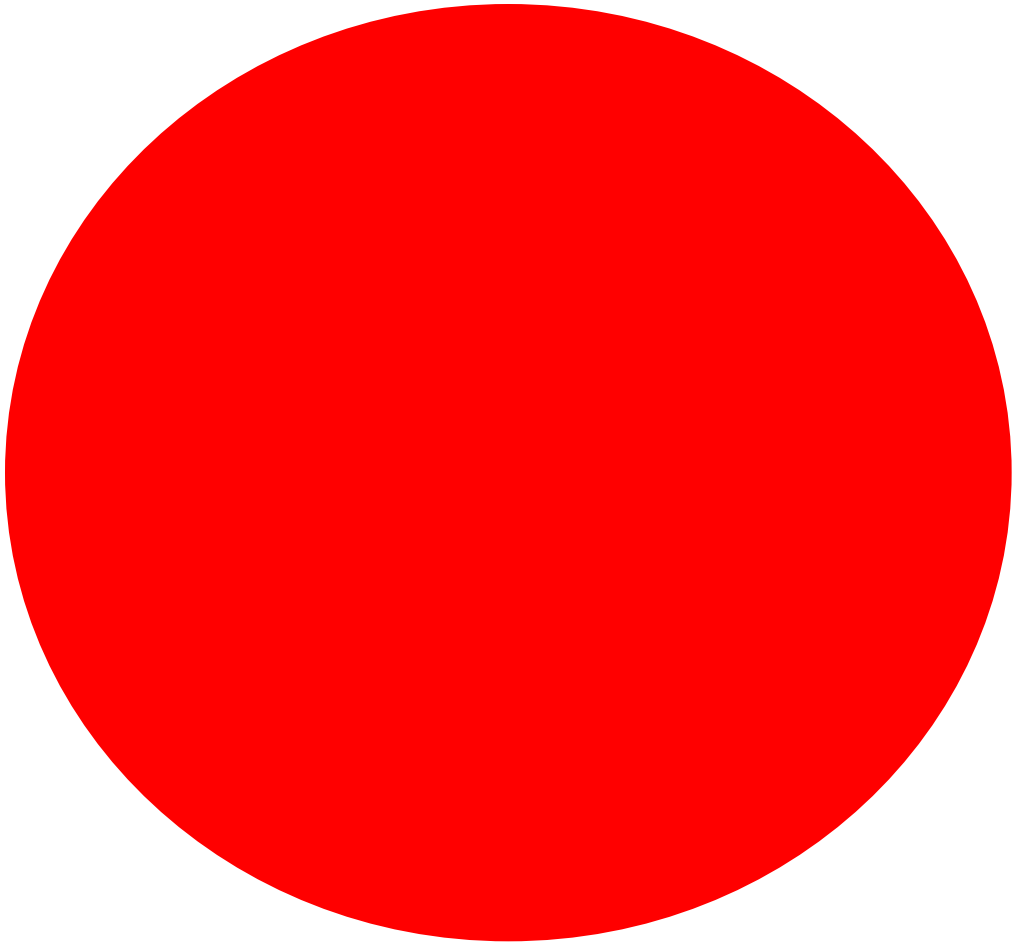

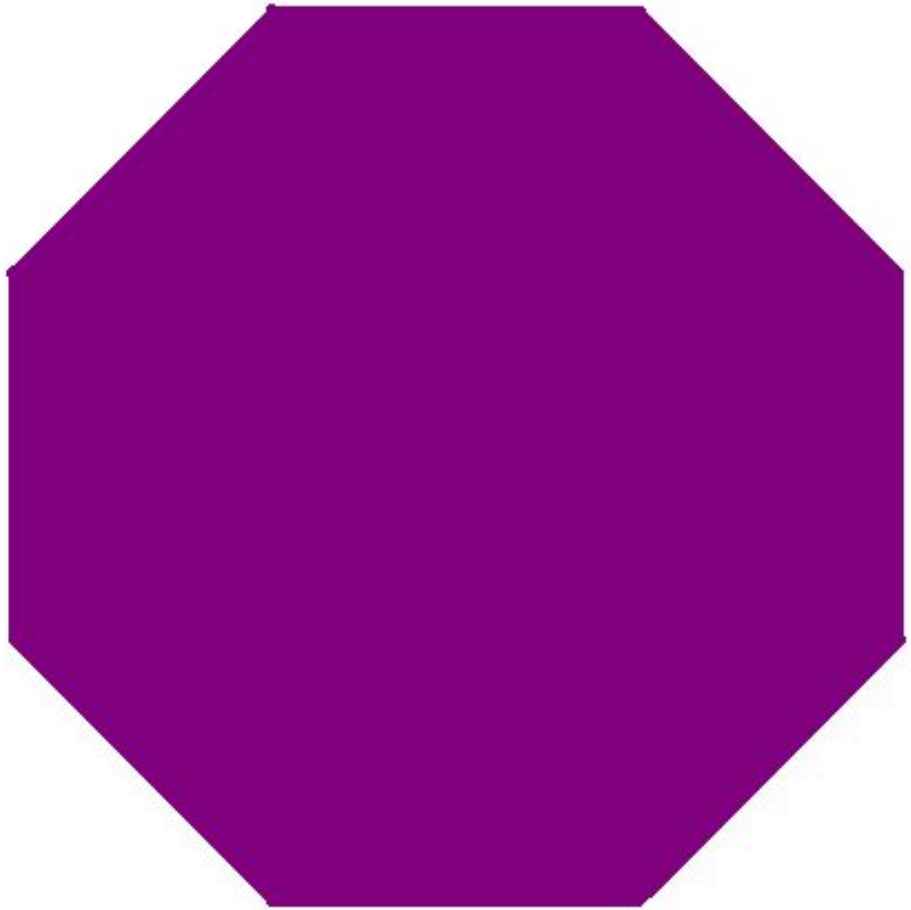

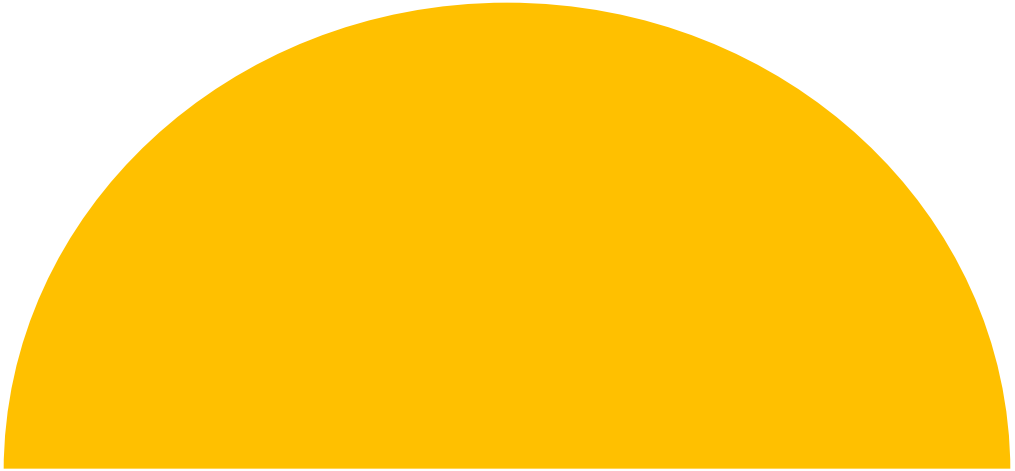

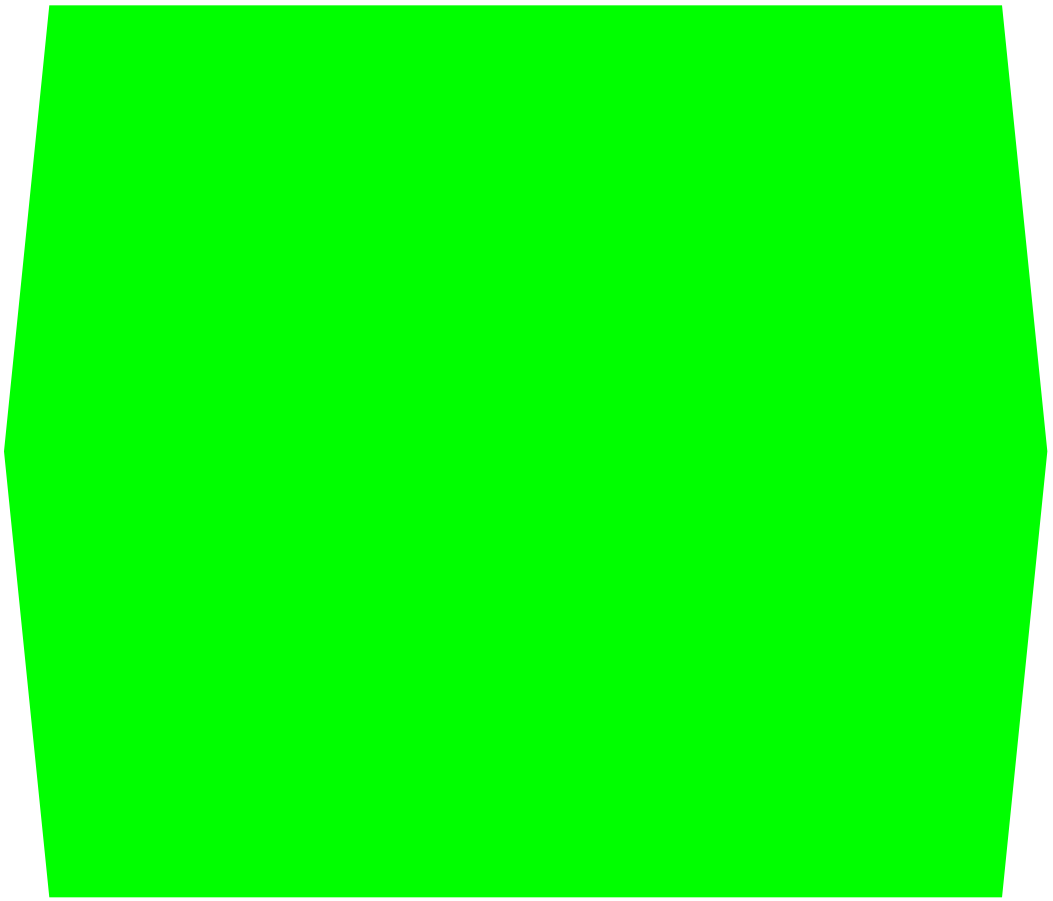

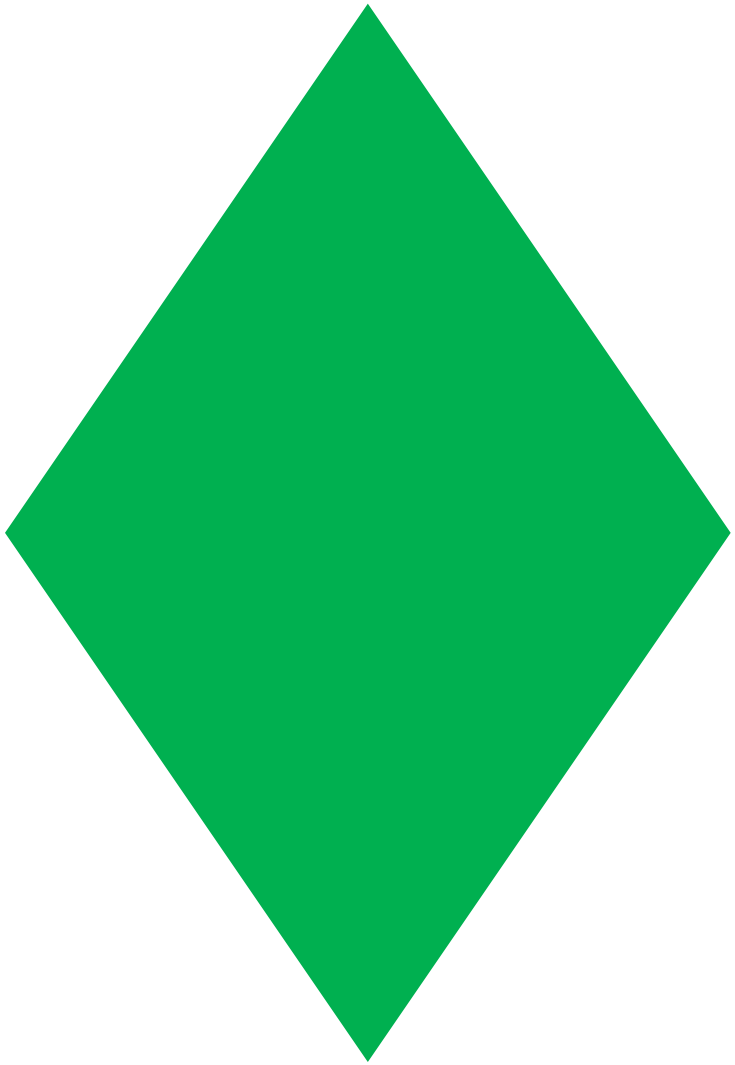

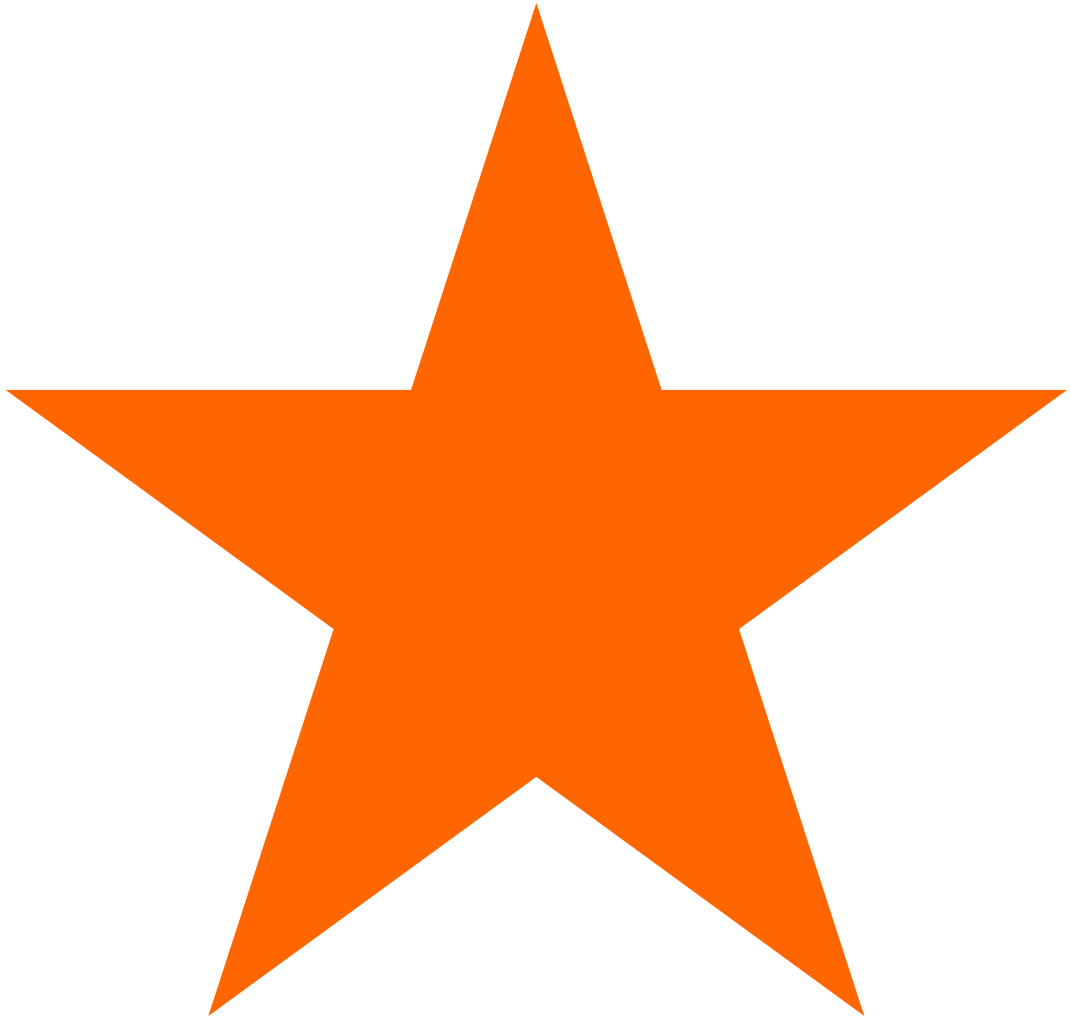

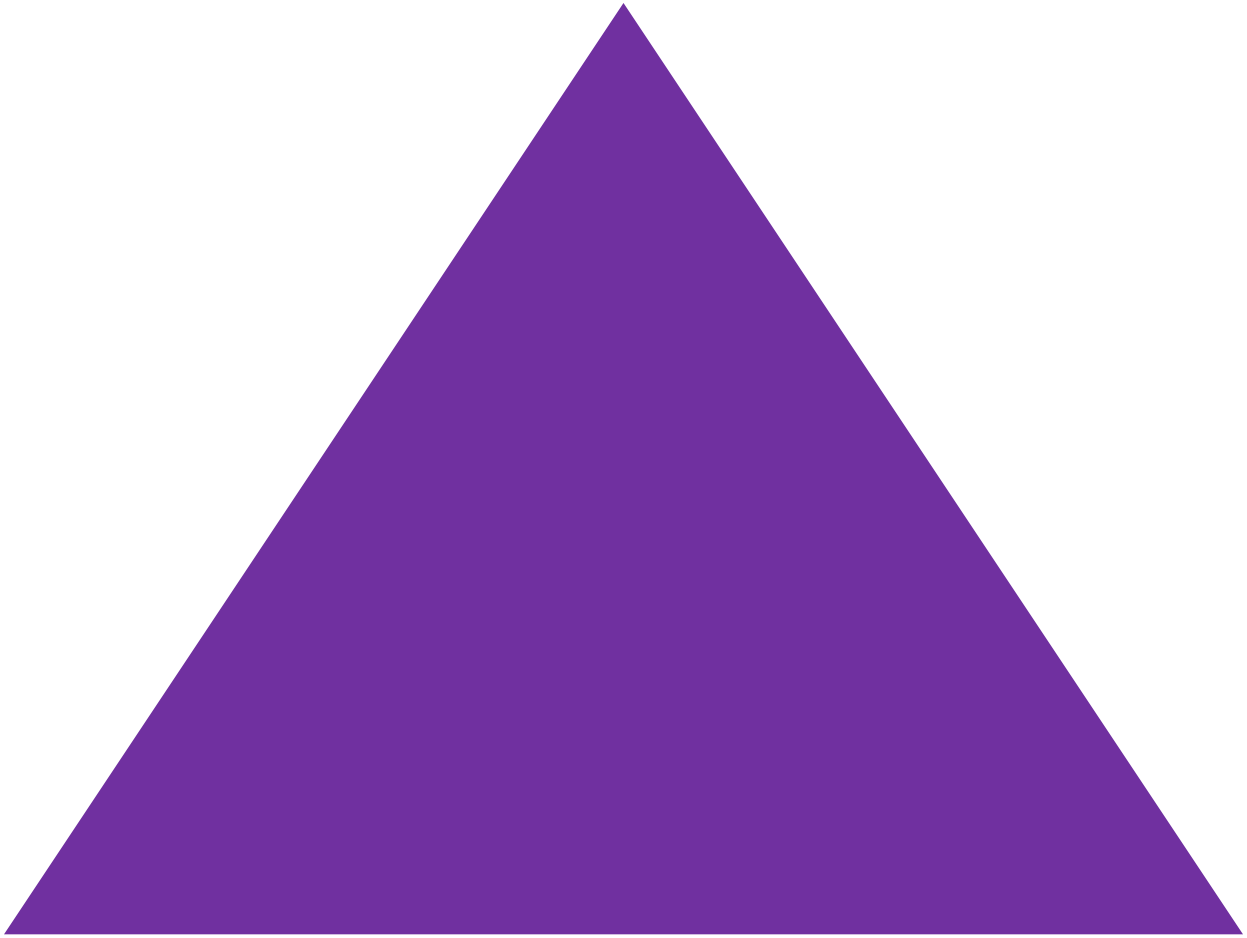

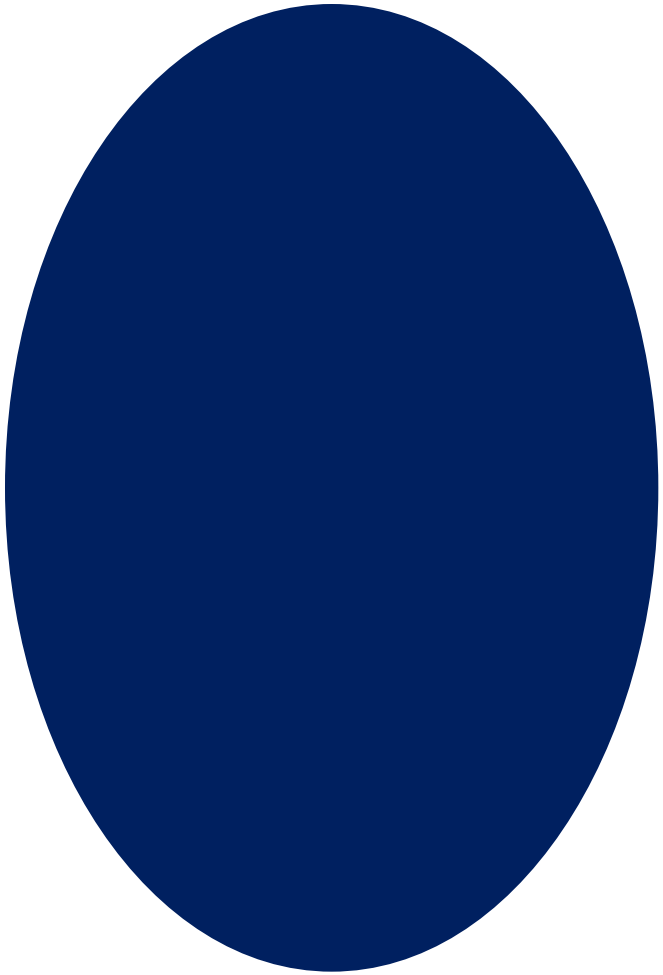

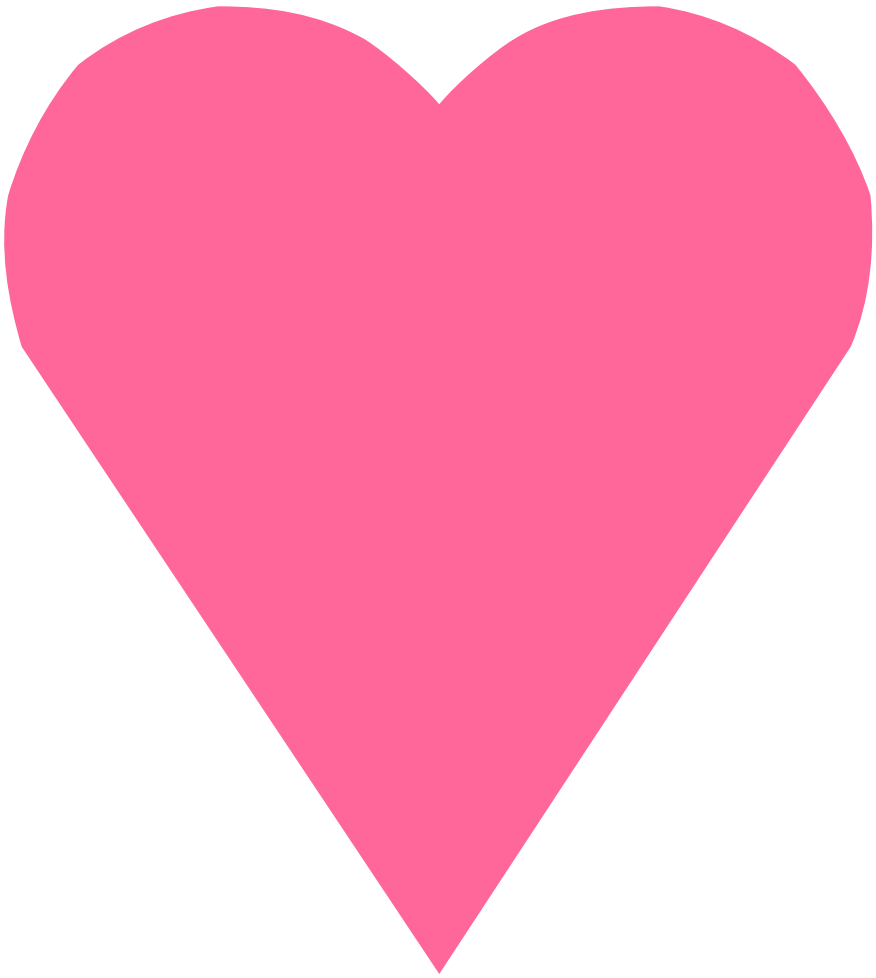

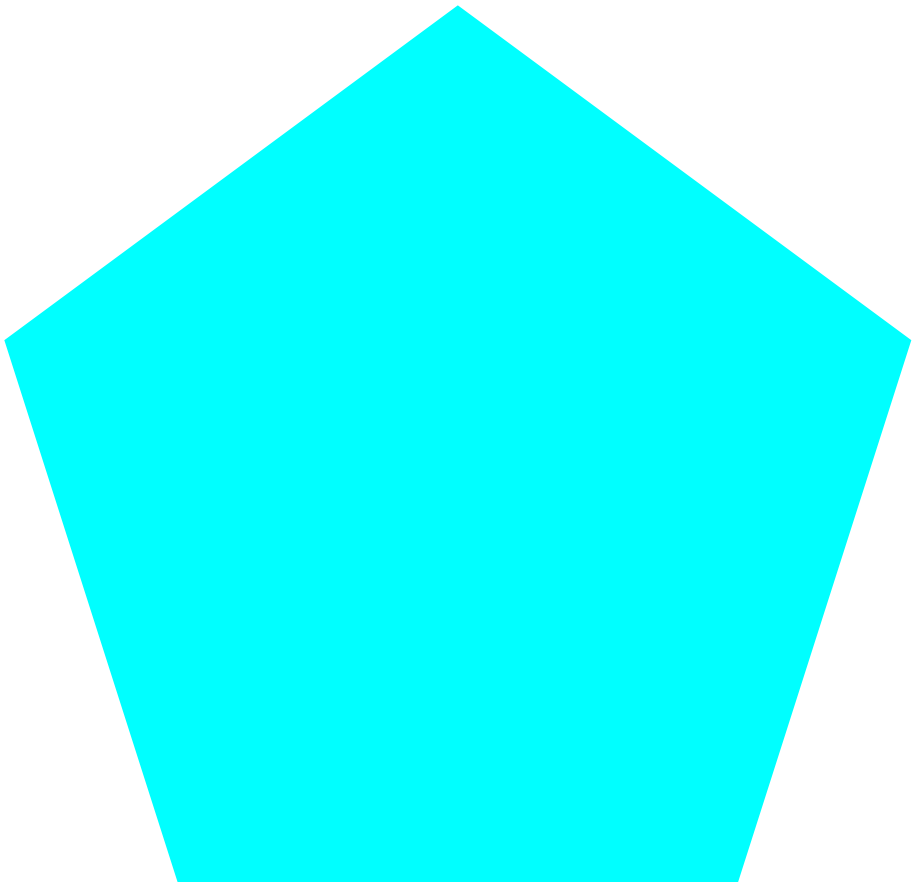

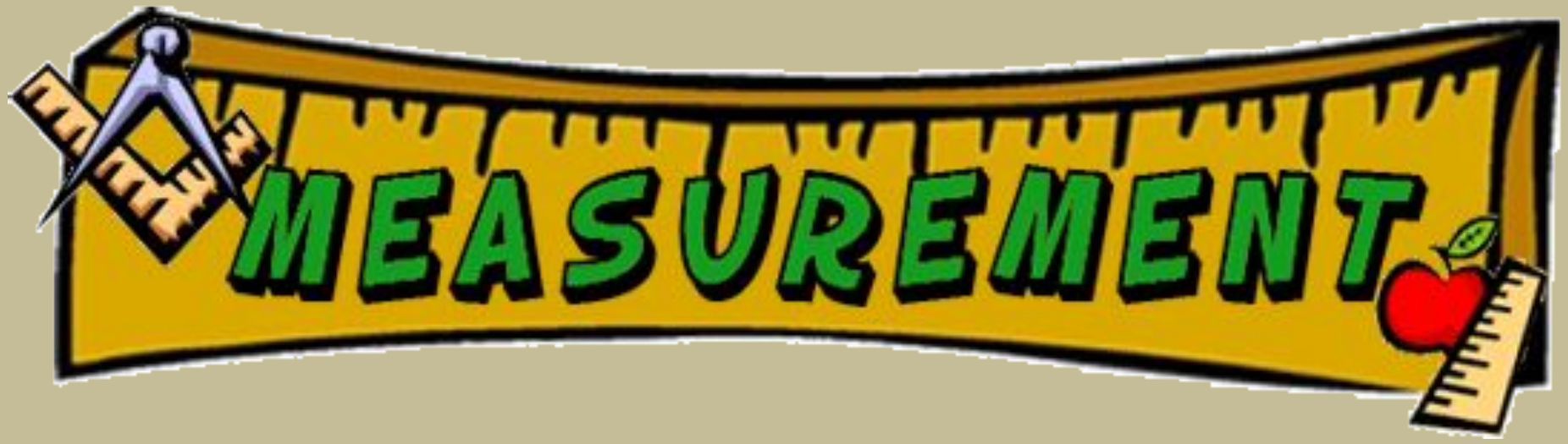

Comparing…

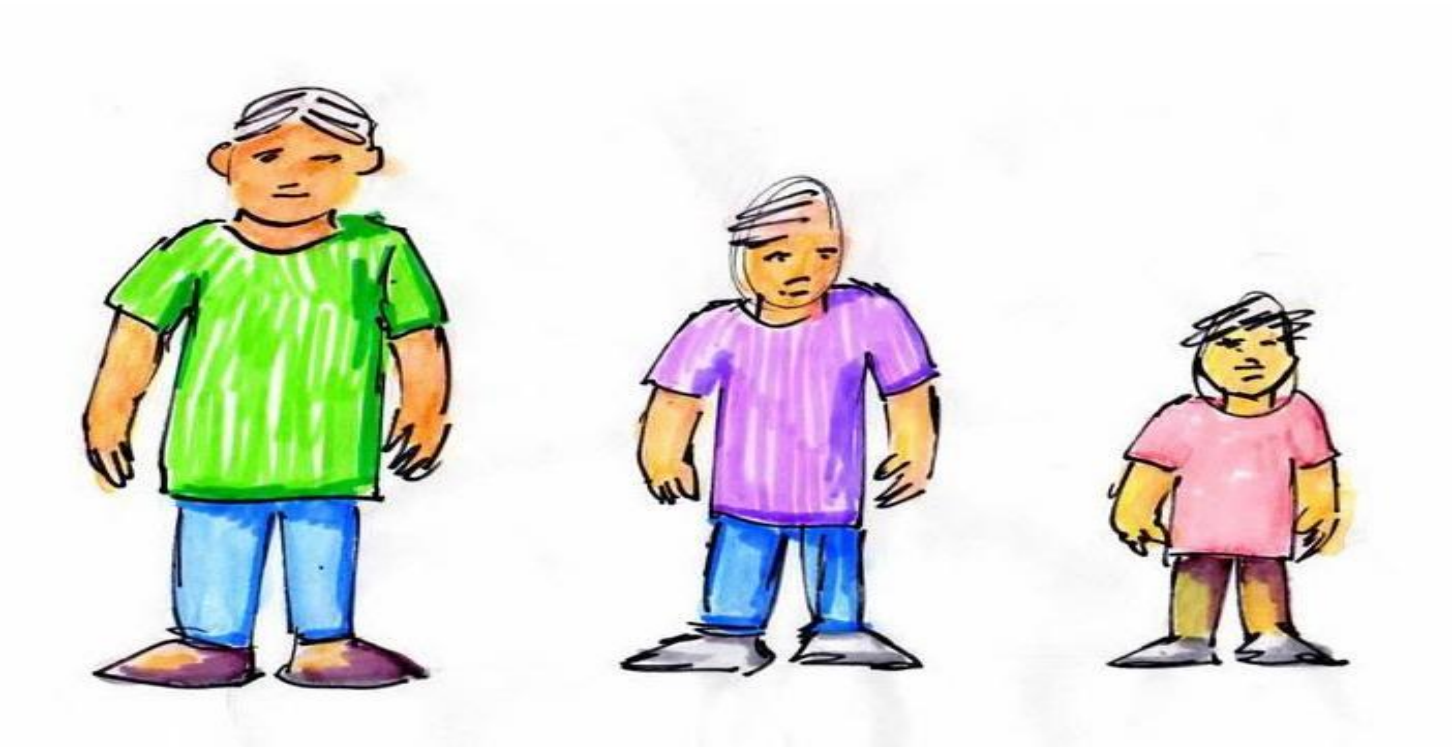

short shorter shortest

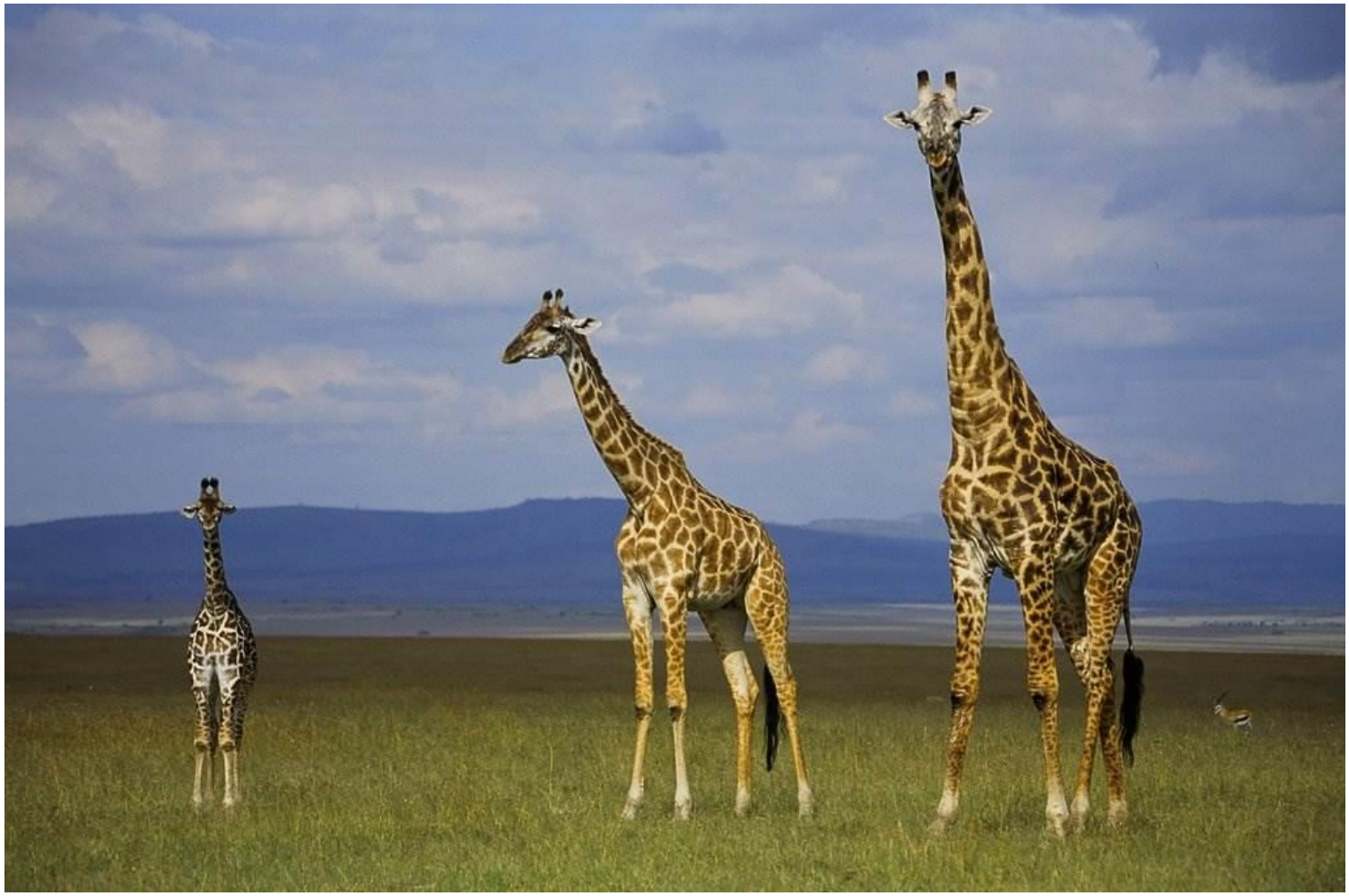

tall taller tallest

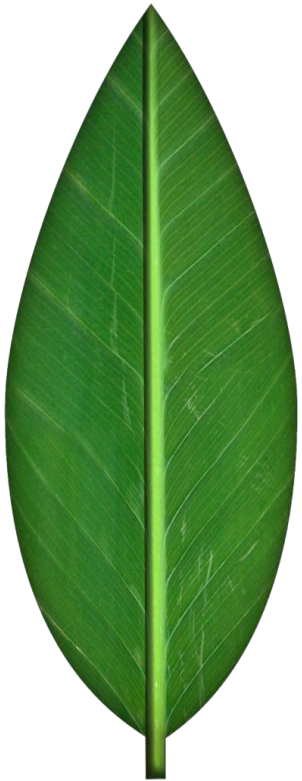

wide

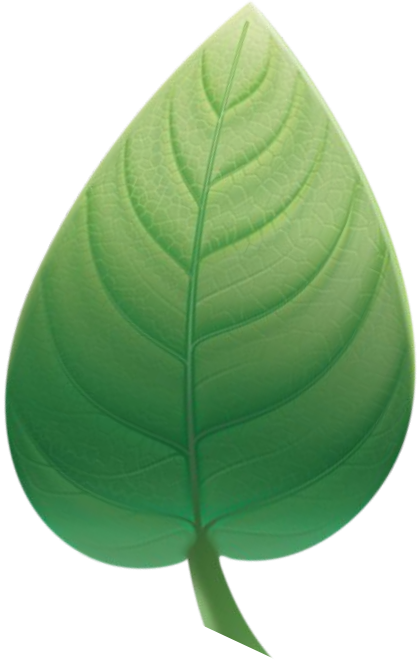

wider

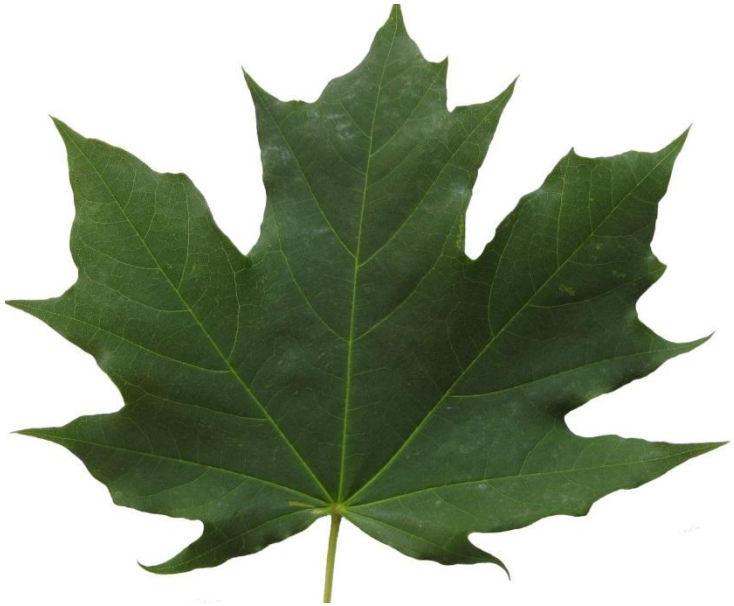

widest

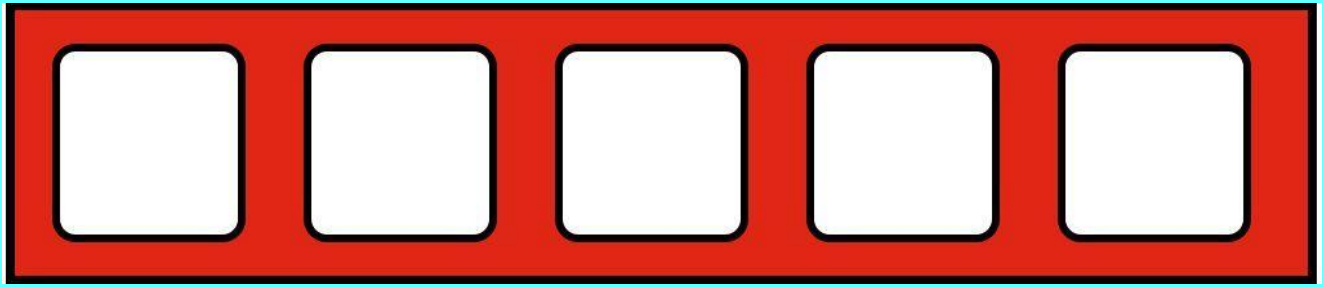

5 Frame…

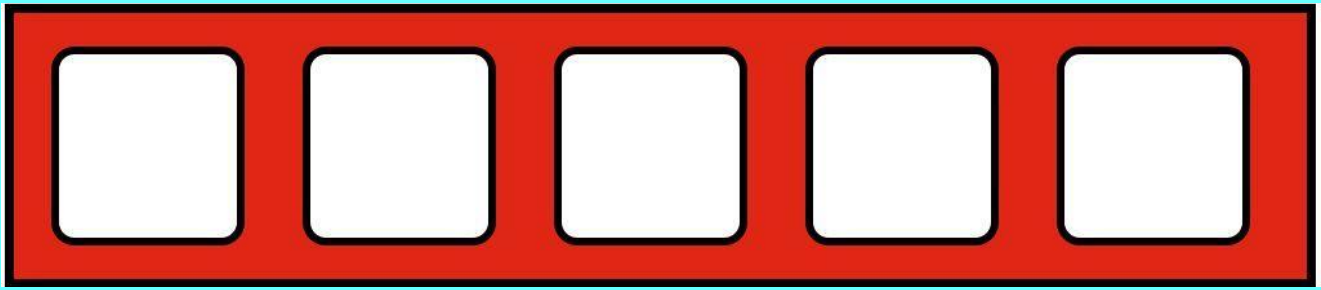

4 less than 5

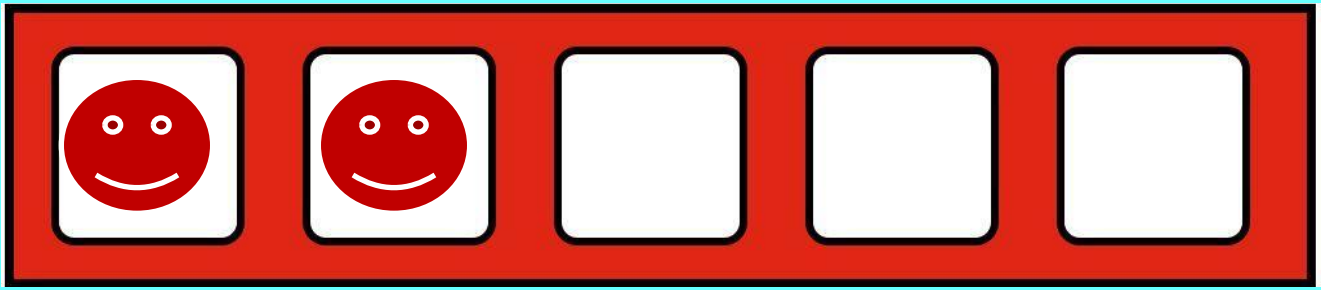

3 less than 5

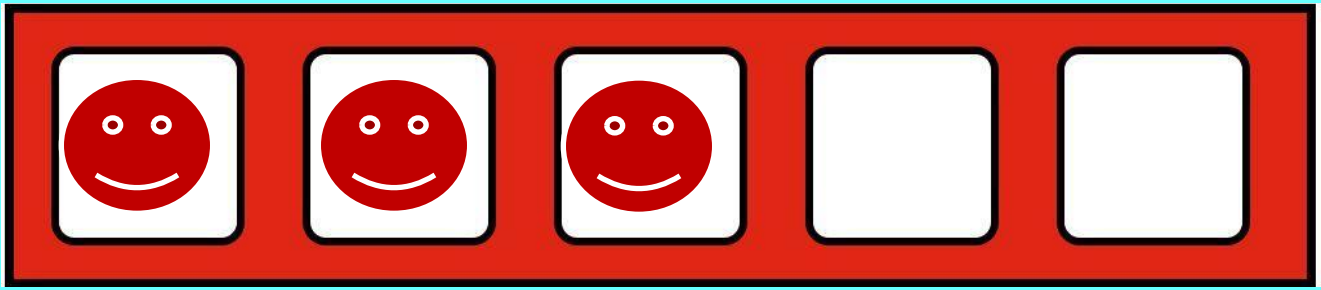

2 less than 5

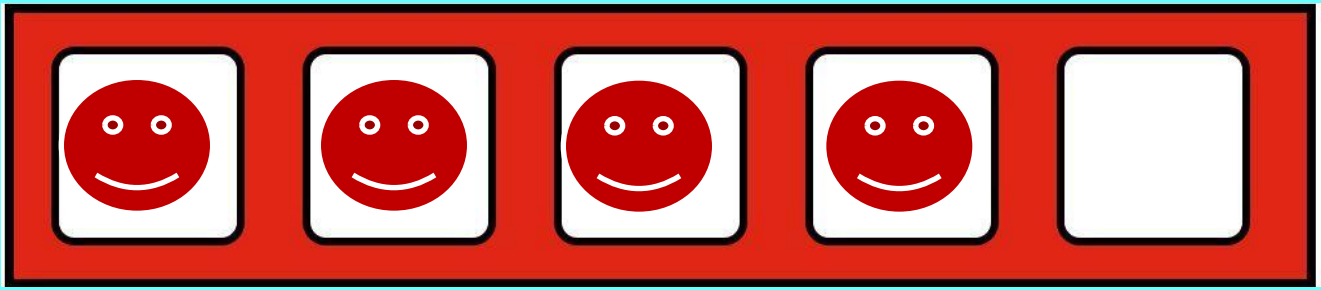

1 less than 5

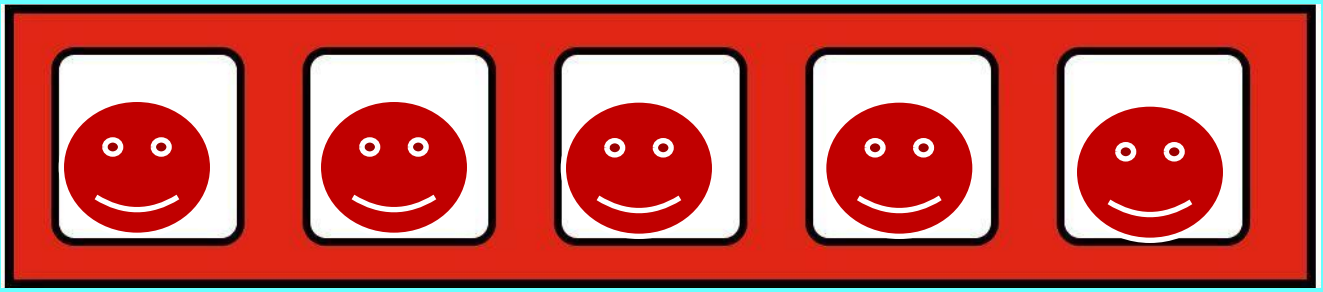

5 is exactly the same as 5

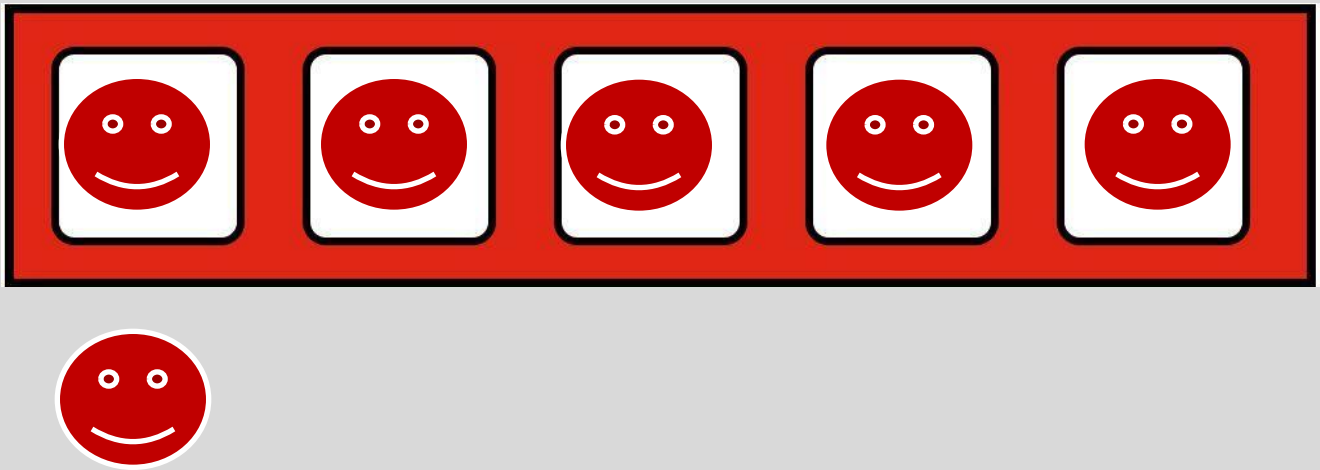

5 and 1 more

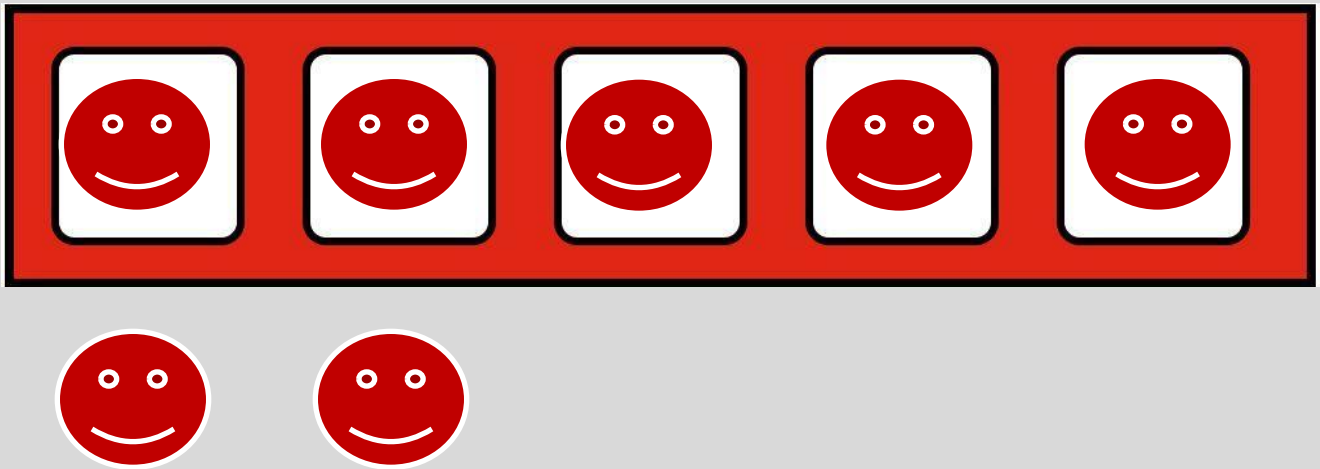

5 and 2 more

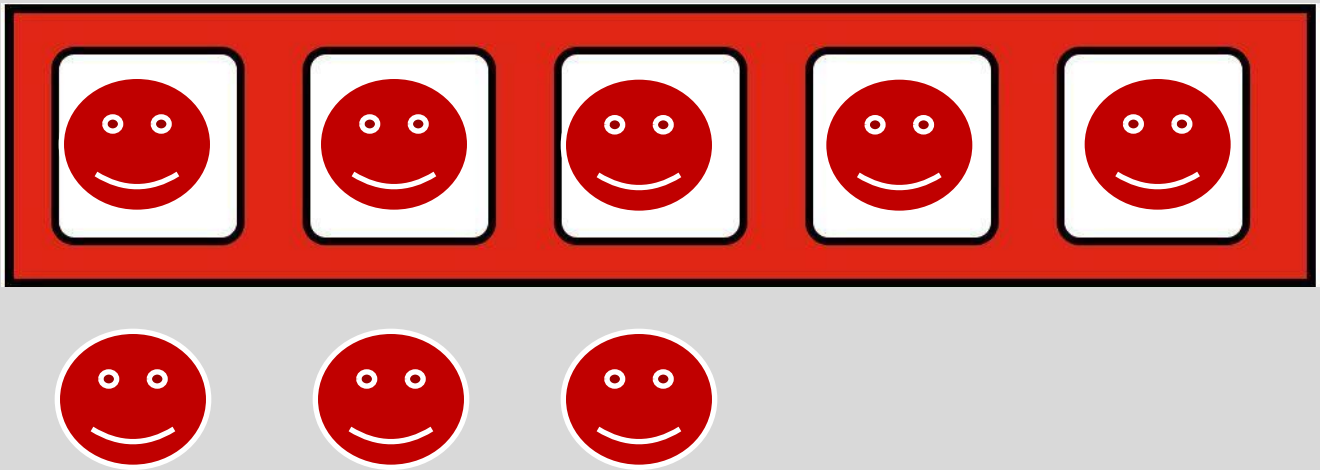

5 and 3 more

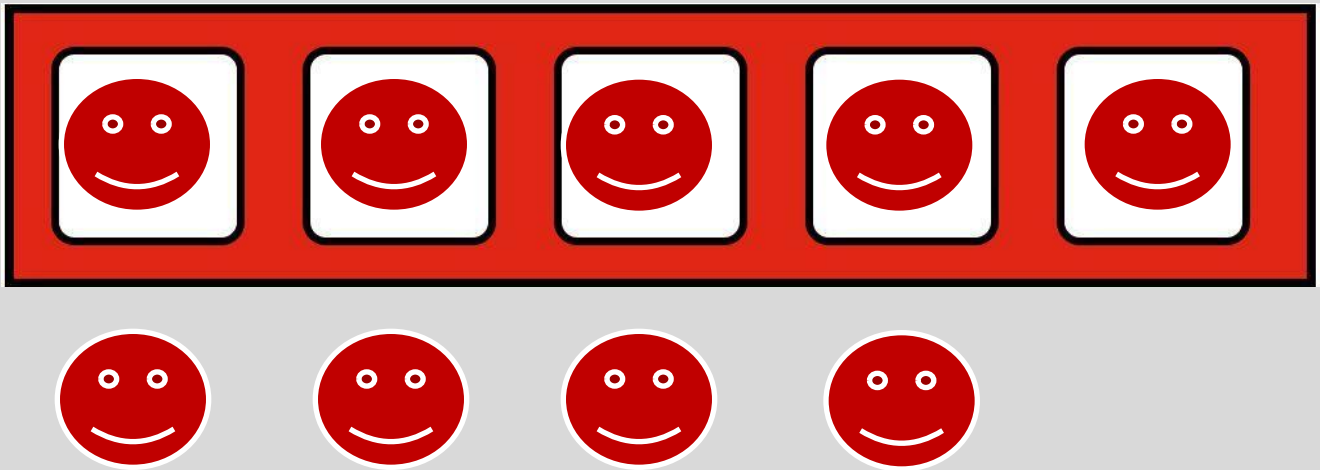

5 and 4 more

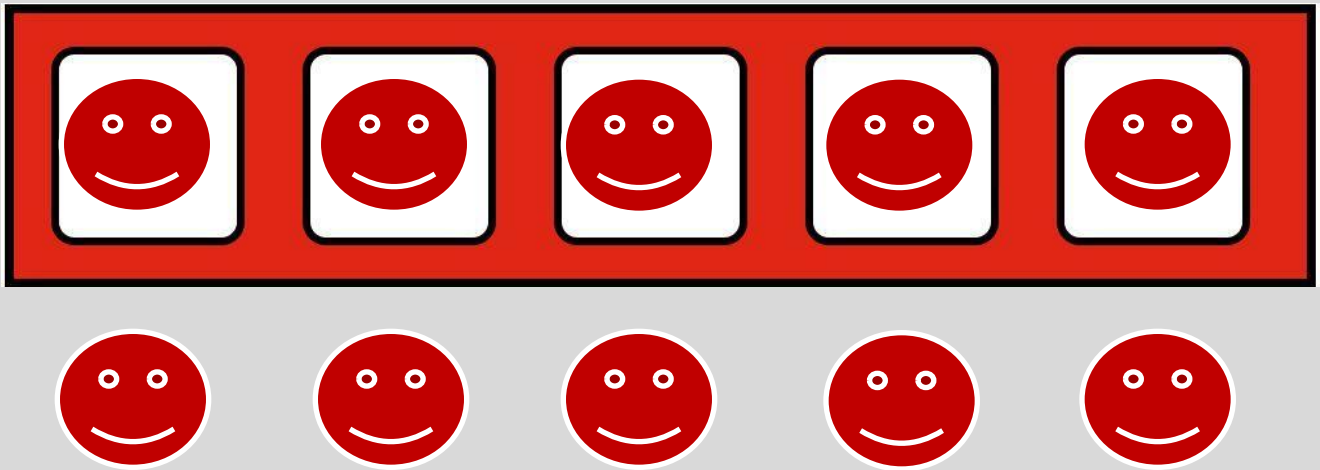

5 and 5 more